1 Her ser du 100 felter. Farv antallet, der er angivet i regne-stykket og find ud af, hvor mange der mangler.

Mattip om

100-venner 2

31 + 69 = 100

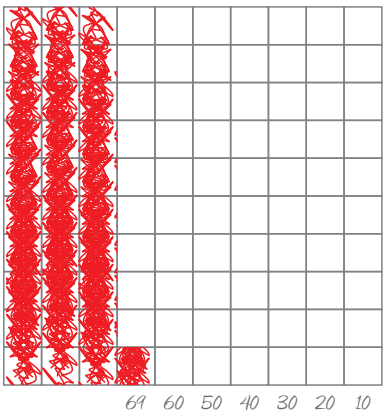

45 + = 100

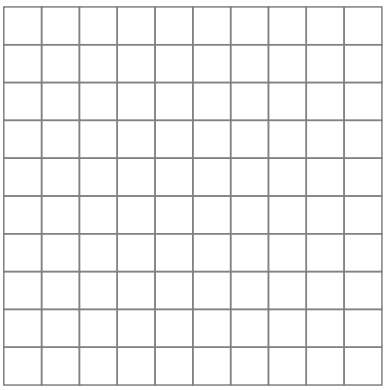

67 + = 100

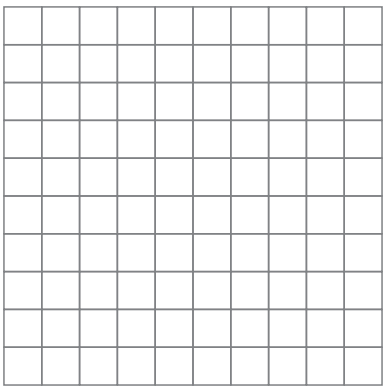

22 + = 100

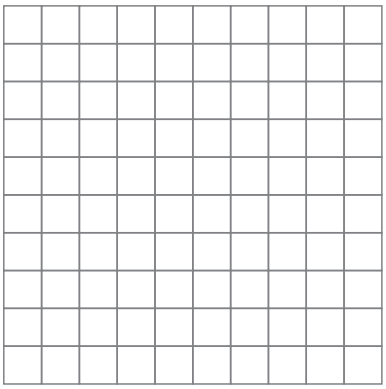

76 + = 100

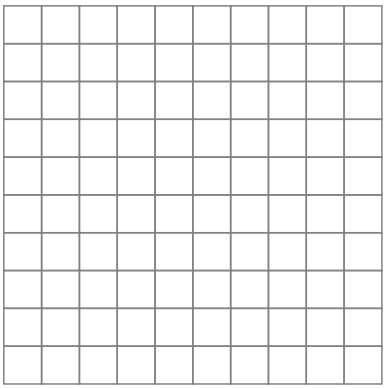

18 + = 100

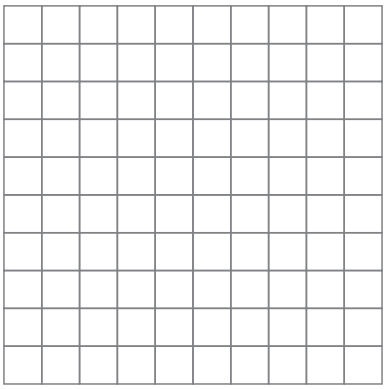

47 + = 100

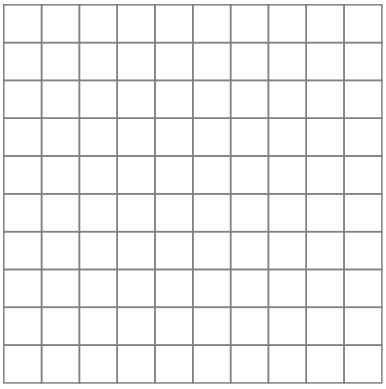

53 + = 100

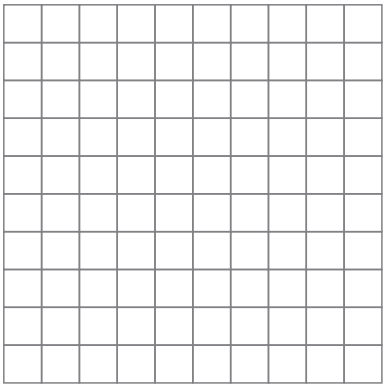

64 + = 100

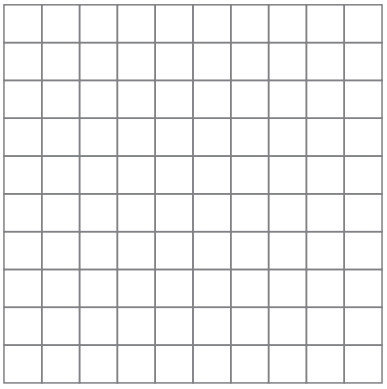

2019 © mattip.dk

Husk at indberette dette ark til Copydan, hvis du er Copydan-skole