Mattip om

Addition 1

Hvor mange i hver kasse? Læg sammen og tegn.

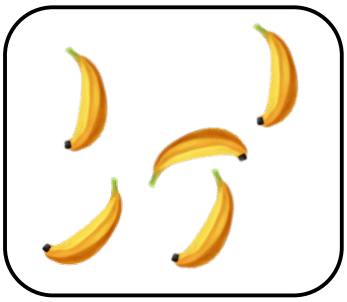

+

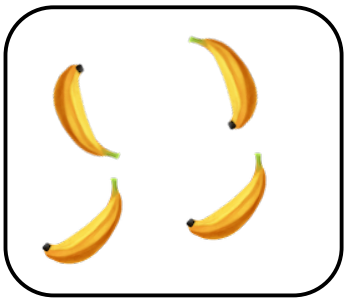

=

= _____ = _____ = _____

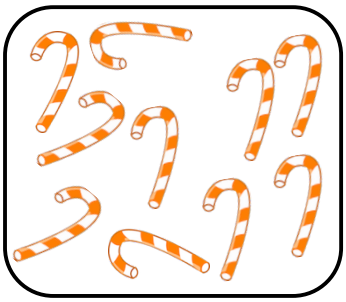

+

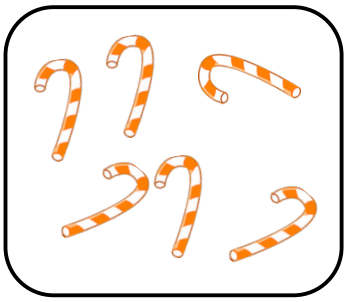

=

= _____ = _____ = _____

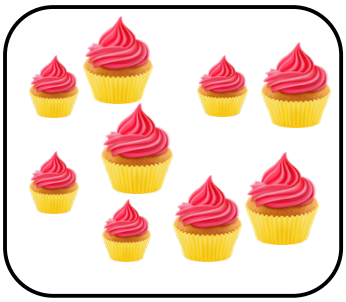

+

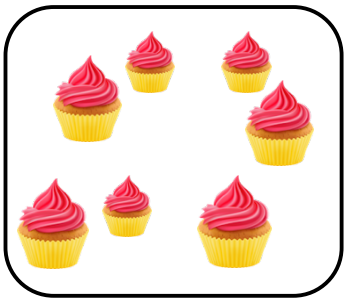

=

= _____ = _____ = _____

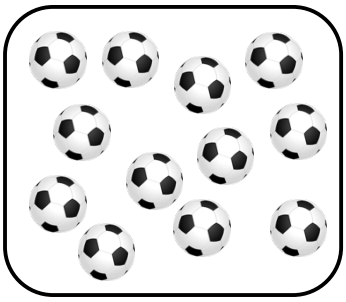

+

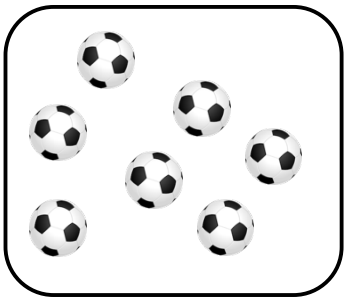

=

= _____ = _____ = _____

2016 © mattip.dk