Arealer 5

Elevark

Opgave 1

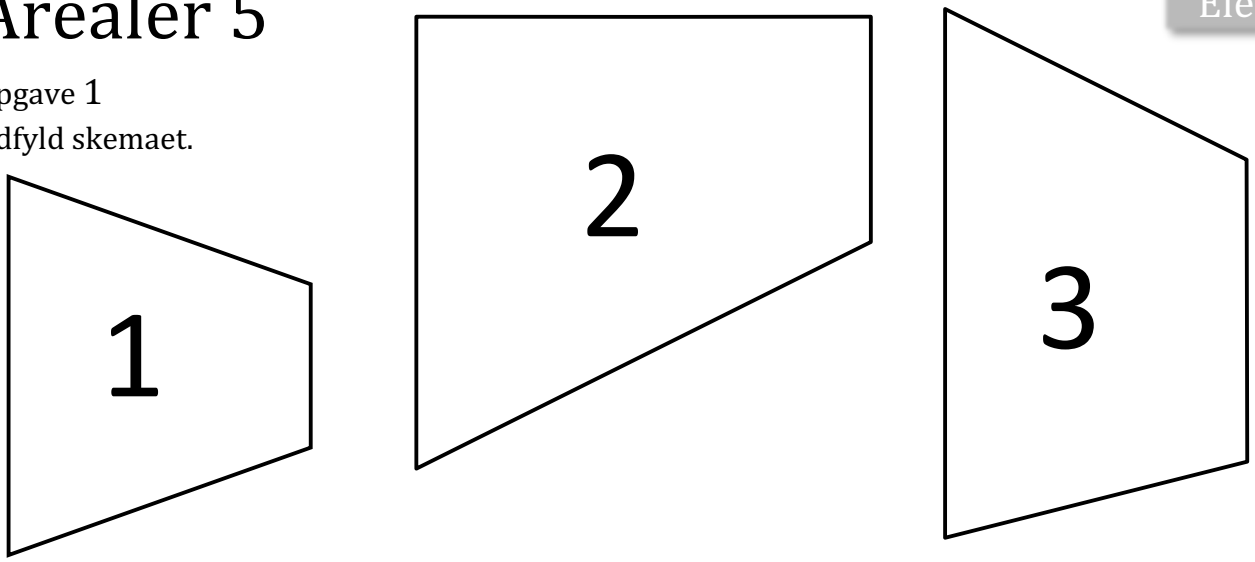

Udfyld skemaet.

Trapez	Side a	Side b	Højde (fra a til b)	$A = \frac{1}{2} \bullet h \bullet (a + b)$	Areal
1					cm^2
2					cm^2
3					cm^2

Opgave 2

Placér din hånd på kvadratcentimeterne og tegn udenom.

Hvor stor er din hånd i cm^2?

= _____cm^2

2016 © mattip.dk