Geometri 20

Elevark

Find højder (se figur A), areal og omkreds af figurerne herunder.

A

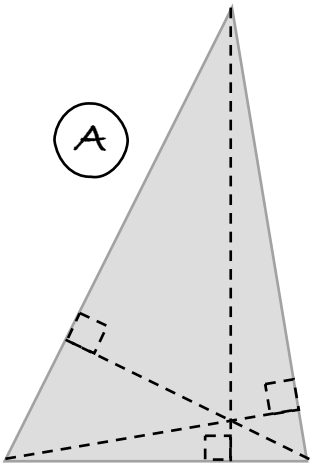

Omkreds: _____ cm

Areal: _____ cm^2

B

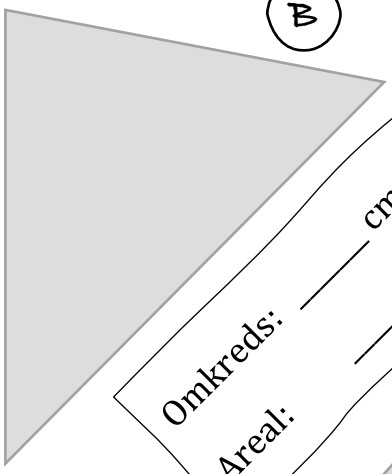

Omkreds: _____ cm

Areal: _____ cm^2

C

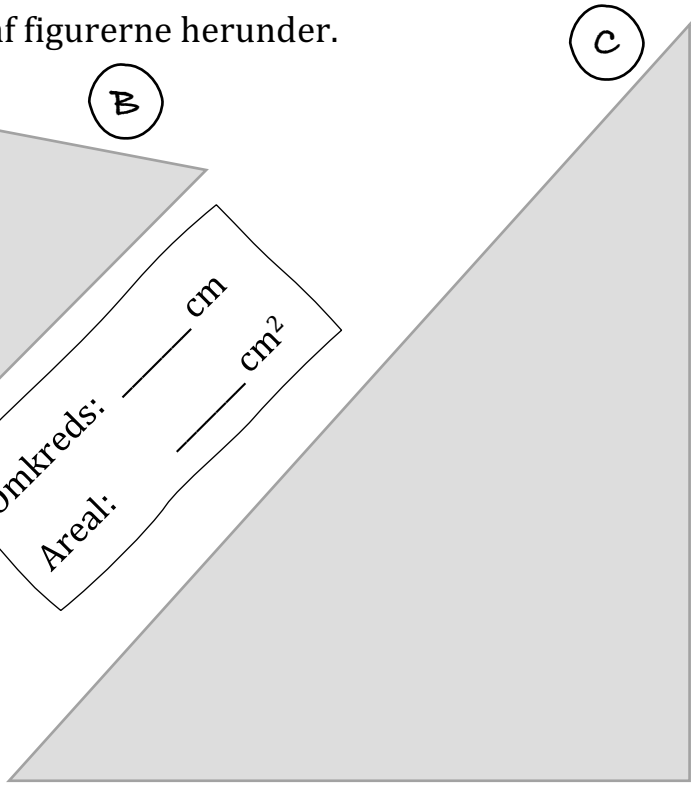

Omkreds: _____ cm

Areal: _____ cm^2

D

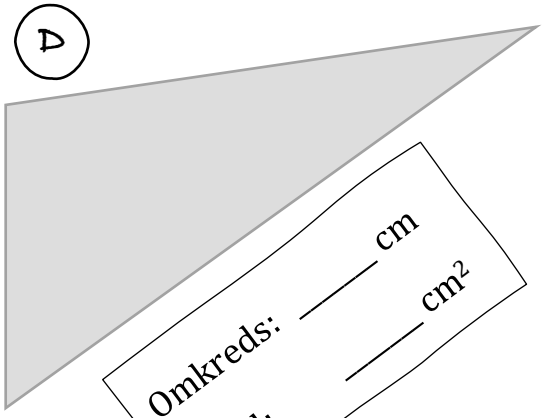

Omkreds: _____ cm

Areal: _____ cm^2

E

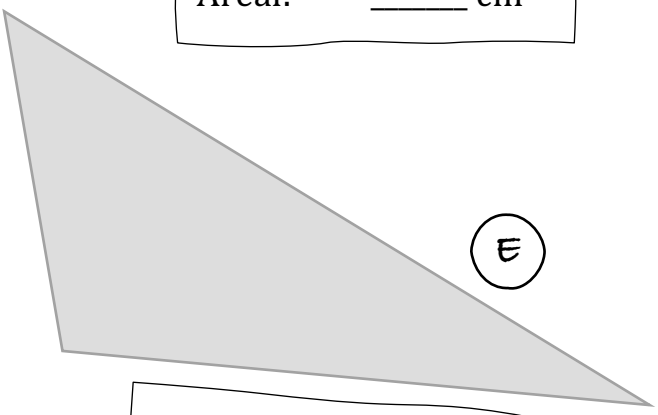

Omkreds: _____ cm

Areal: _____ cm^2

F

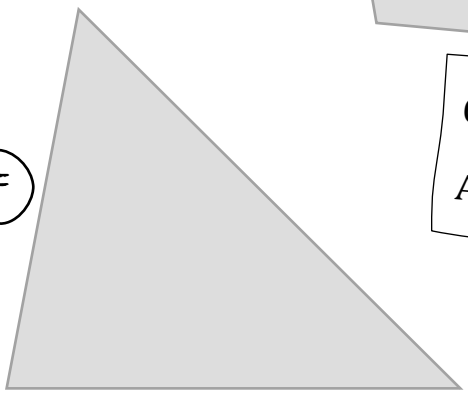

Omkreds: _____ cm

Areal: _____ cm^2

2020 © mattip.dk

Husk at indberette dette ark til Copydan, hvis din skole er udvalgt til det.

Geometri 21

Elevark

Find højder (se figur A), areal og omkreds af figurerne herunder.

A

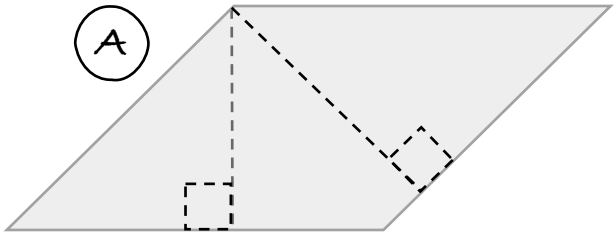

Omkreds: _____ cm

Areal: _____ cm^2

B

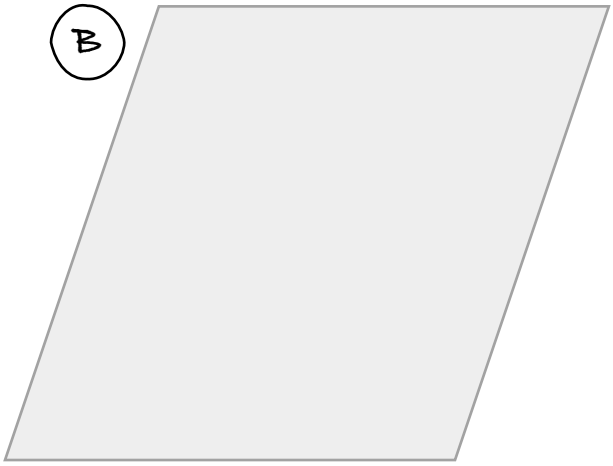

Omkreds: _____ cm

Areal: _____ cm^2

C

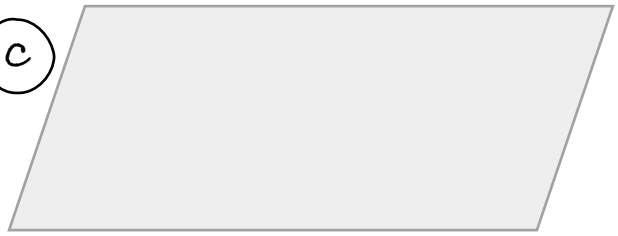

Omkreds: _____ cm

Areal: _____ cm^2

D

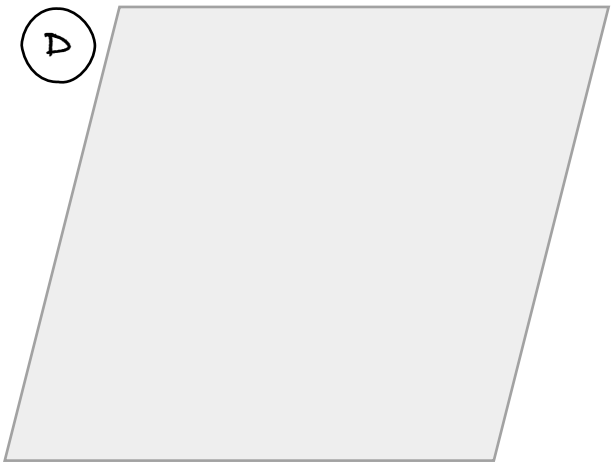

Omkreds: _____ cm

Areal: _____ cm^2

E

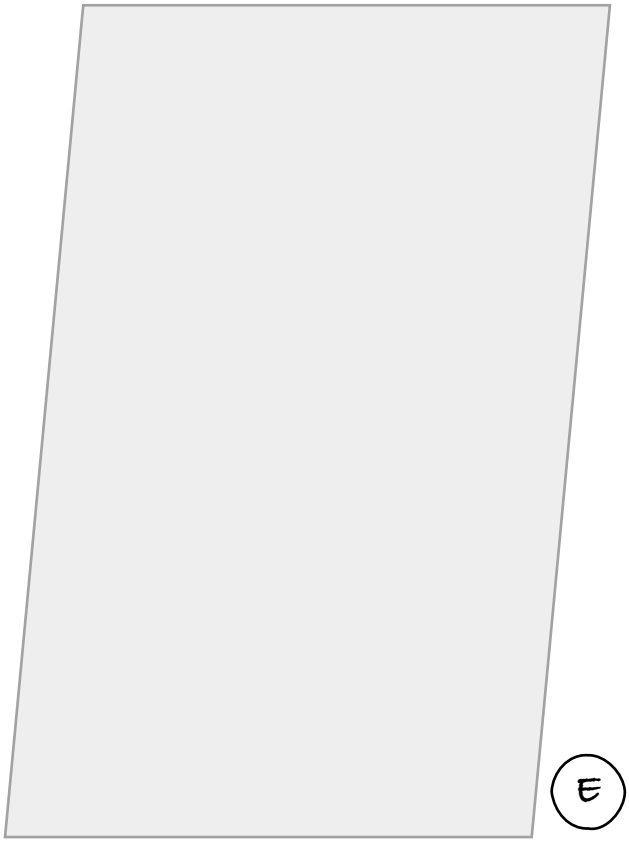

Omkreds: _____ cm

Areal: _____ cm^2

2020 © mattip.dk

Husk at indberette dette ark til Copydan, hvis din skole er udvalgt til det.

Geometri 22

Elevark

Find højder (se figur A), areal og omkreds af figurerne herunder.

A

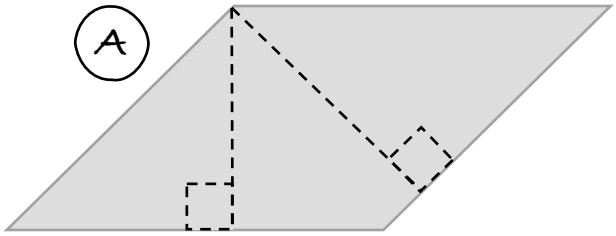

Omkreds: _____ cm

Areal: _____ cm^2

B

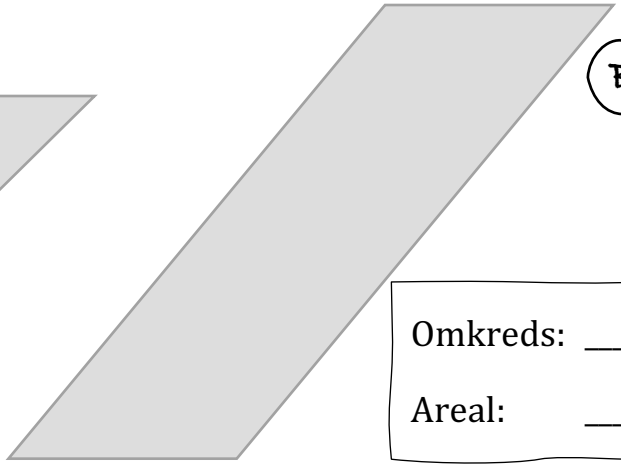

Omkreds: _____ cm

Areal: _____ cm^2

C

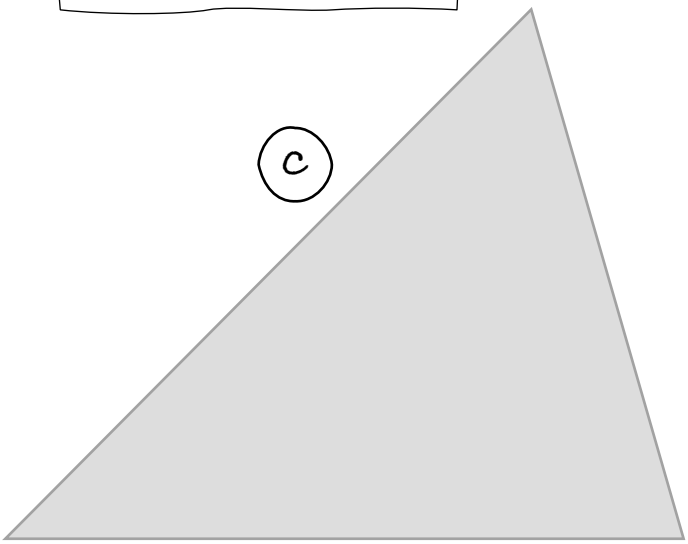

Omkreds: _____ cm

Areal: _____ cm^2

D

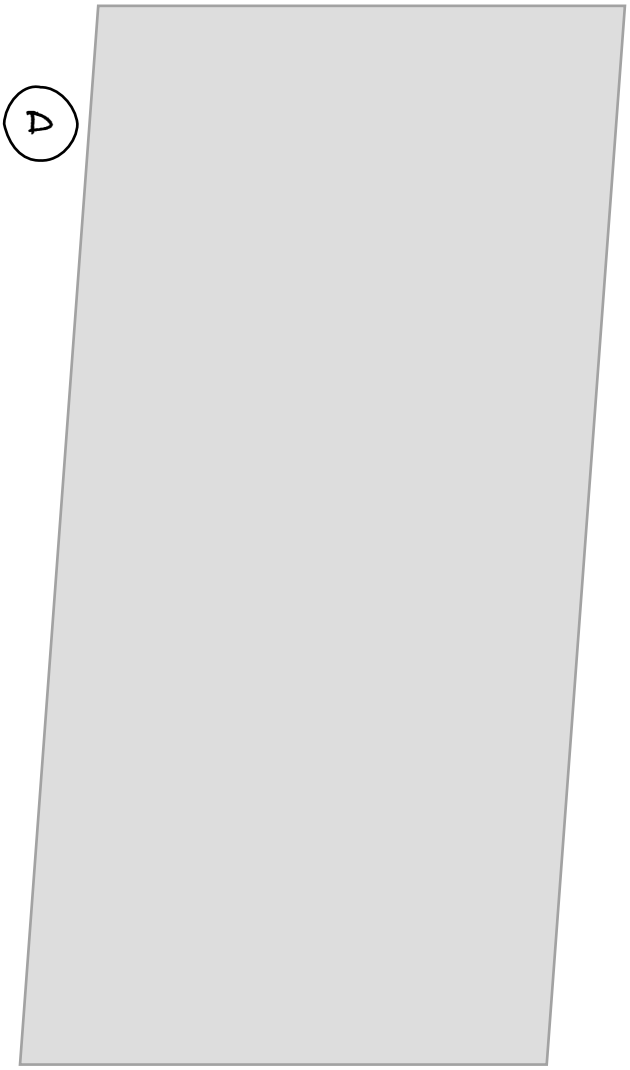

Omkreds: _____ cm

Areal: _____ cm^2

E

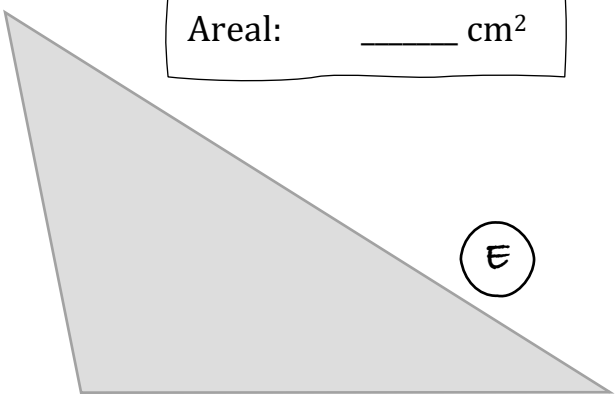

Omkreds: _____ cm

Areal: _____ cm^2

2020 © mattip.dk

Husk at indberette dette ark til Copydan, hvis din skole er udvalgt til det.