Her på siden kan du se nogle før- og efterbilleder. Hvilket minusstykke passer til?

LÆR OM

Lav minusstykker 1

MED MATTIP

FØR	EFTER
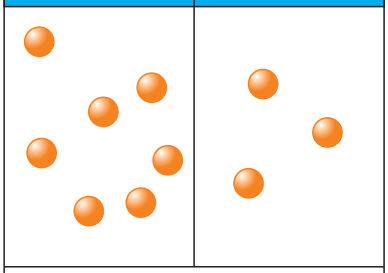	
7 - 4 = 3	

FØR	EFTER
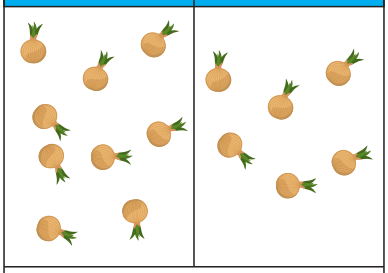	
___ - ___ = ___	

FØR	EFTER
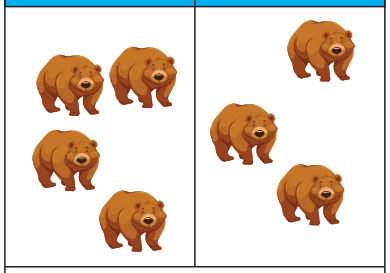	
___ - ___ = ___	

FØR	EFTER
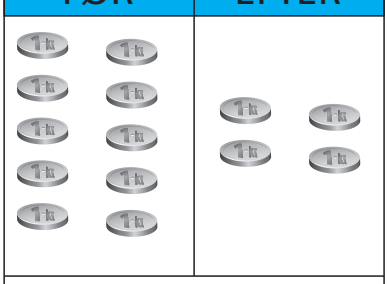	
___ - ___ = ___	

FØR	EFTER
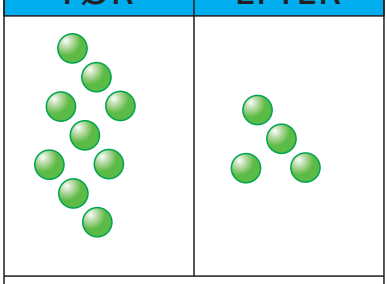	
___ - ___ = ___	

FØR	EFTER
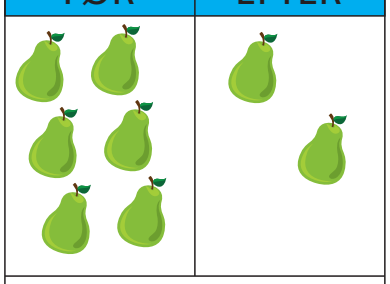	
___ - ___ = ___	

FØR	EFTER
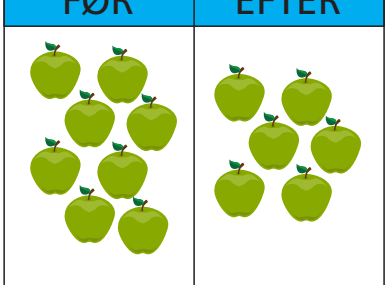	
___ - ___ = ___	

FØR	EFTER
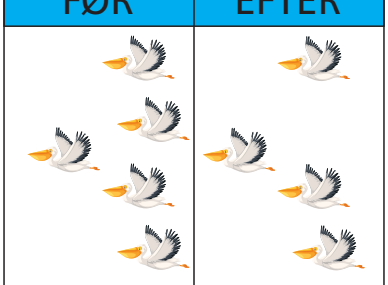	
___ - ___ = ___	

FØR	EFTER
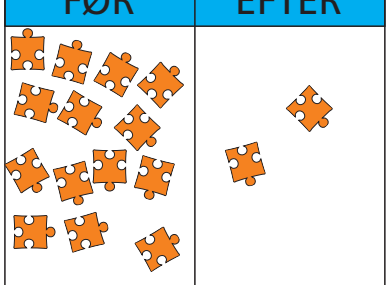	
___ - ___ = ___	

FØR	EFTER
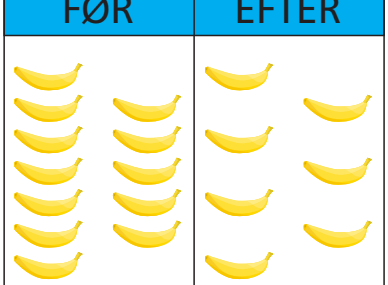	
___ - ___ = ___	

FØR	EFTER
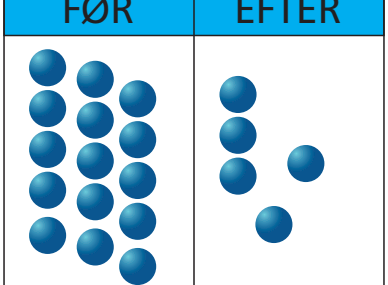	
___ - ___ = ___	

FØR	EFTER
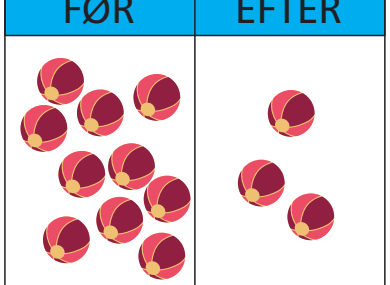	
___ - ___ = ___	

2019 © mattip.dk

Husk at indberette dette ark til Copydan, hvis du er Copydan-skole