Hvor mange vinduer er der i hver bygning?

Vis hvordan du regner.

REGN
Multiplikation med vinduer 6
MED MATTIP

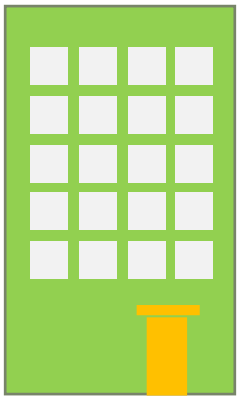

a)

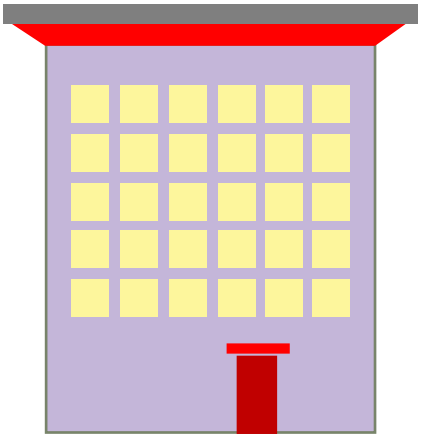

b)

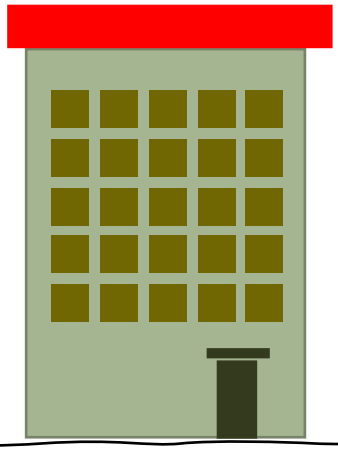

c)

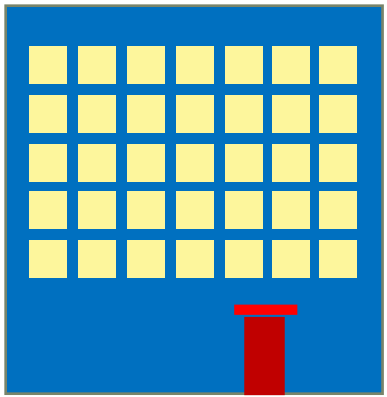

d)

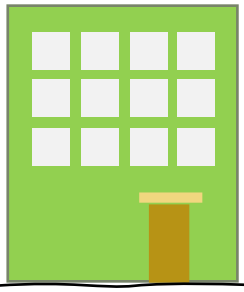

e)

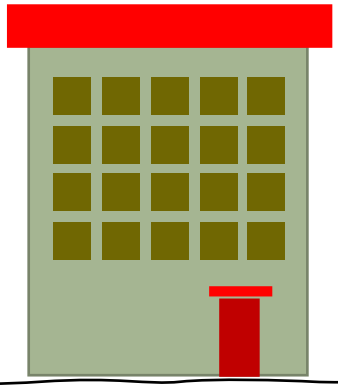

f)

2020 © mattip.dk

Husk at indberette dette ark til Copydan, hvis du er Copydan-skole.

Hvor mange vinduer er der i hver bygning?

Vis hvordan du regner.

REGN
Multiplikation med vinduer 7
MED MATTIP

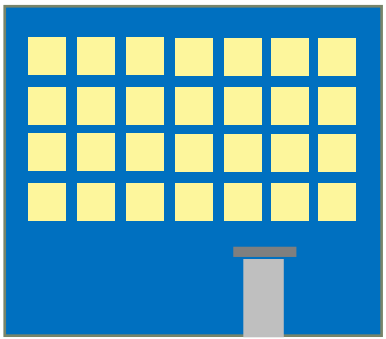

a)

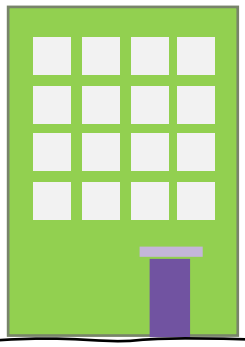

b)

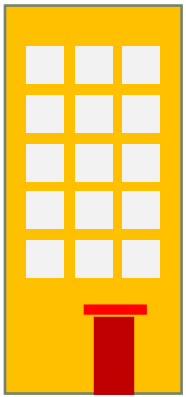

c)

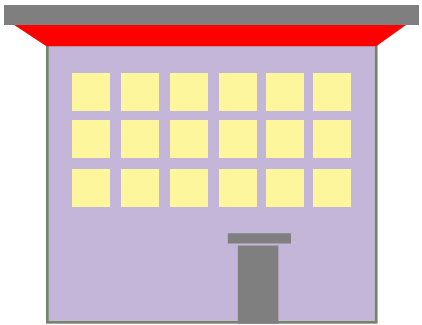

d)

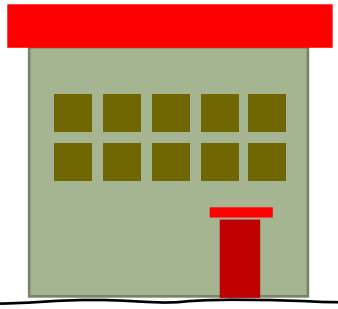

e)

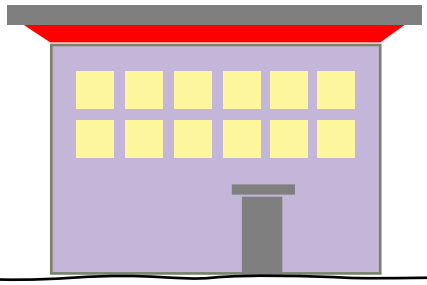

f)

2020 © mattip.dk

Husk at indberette dette ark til Copydan, hvis du er Copydan-skole.

Hvor mange vinduer er der i hver bygning?

Vis hvordan du regner.

REGN
Multiplikation med vinduer 8
MED MATTIP

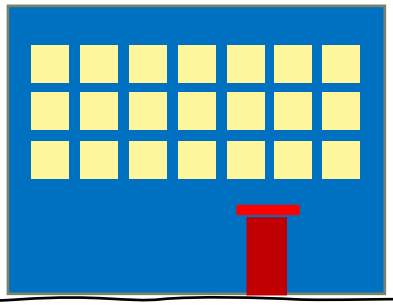

a)

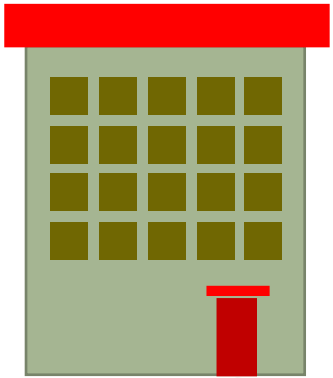

b)

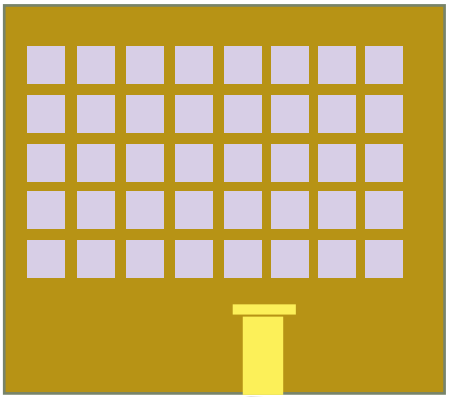

c)

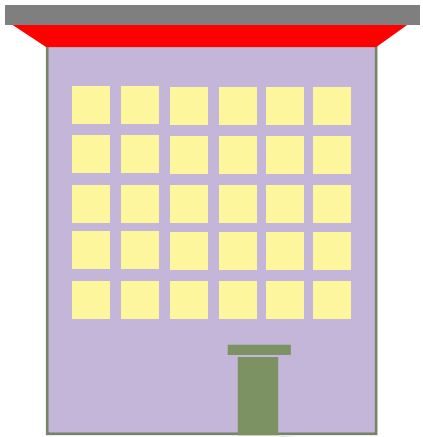

d)

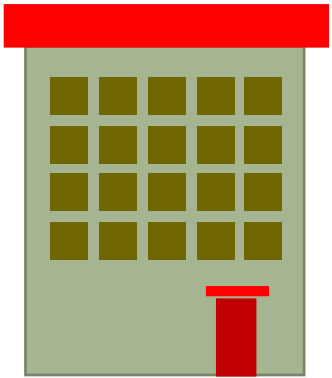

e)

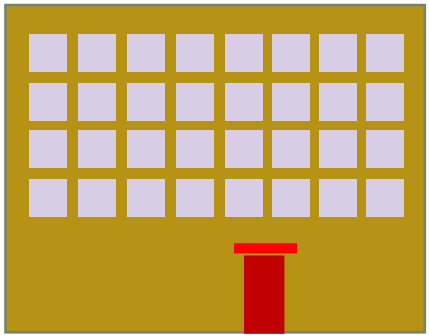

f)

2020 © mattip.dk

Husk at indberette dette ark til Copydan, hvis du er Copydan-skole.