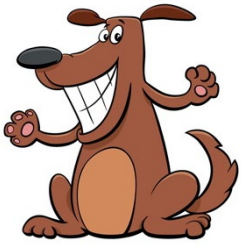

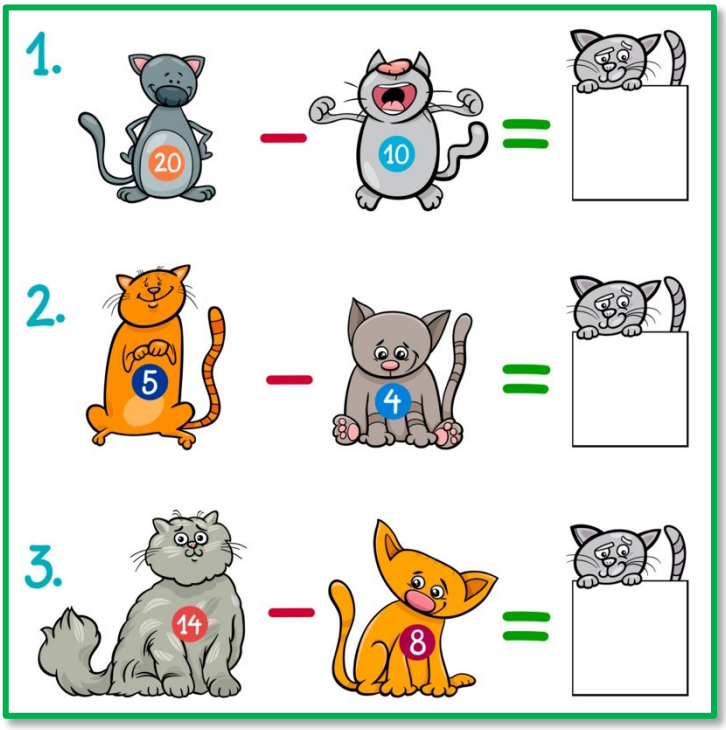

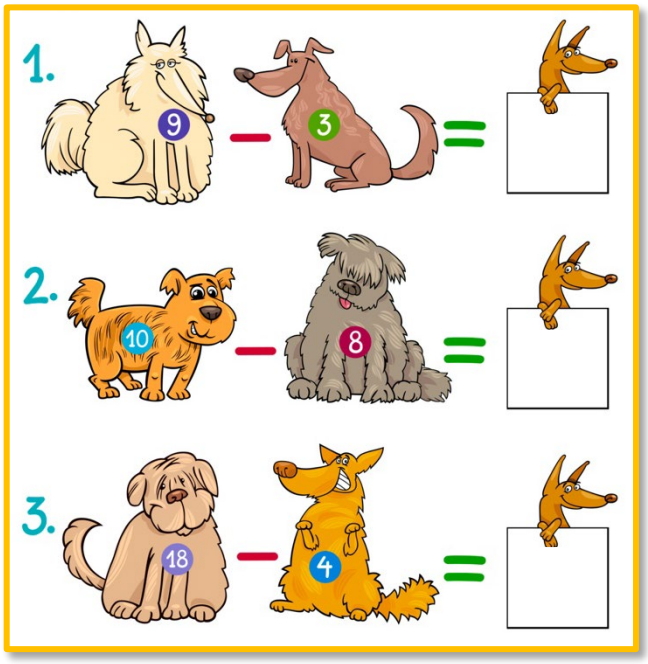

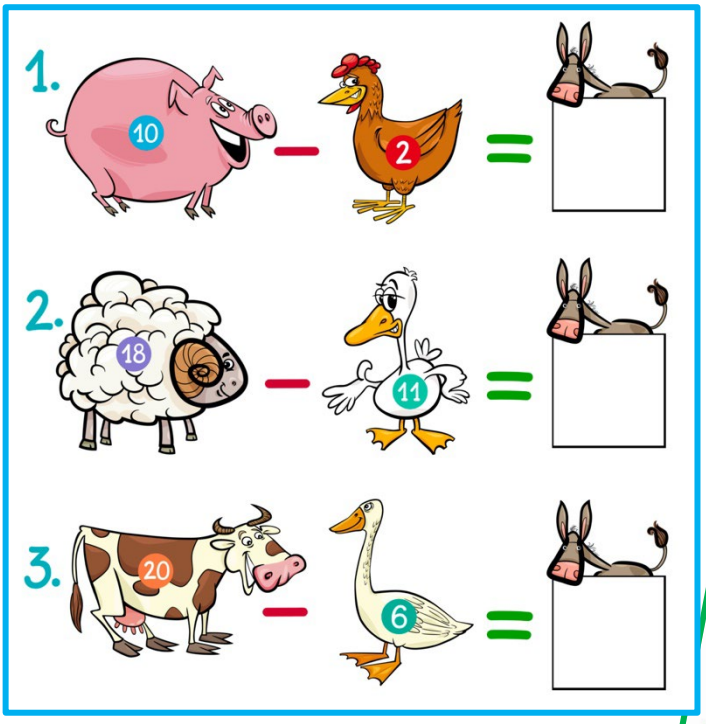

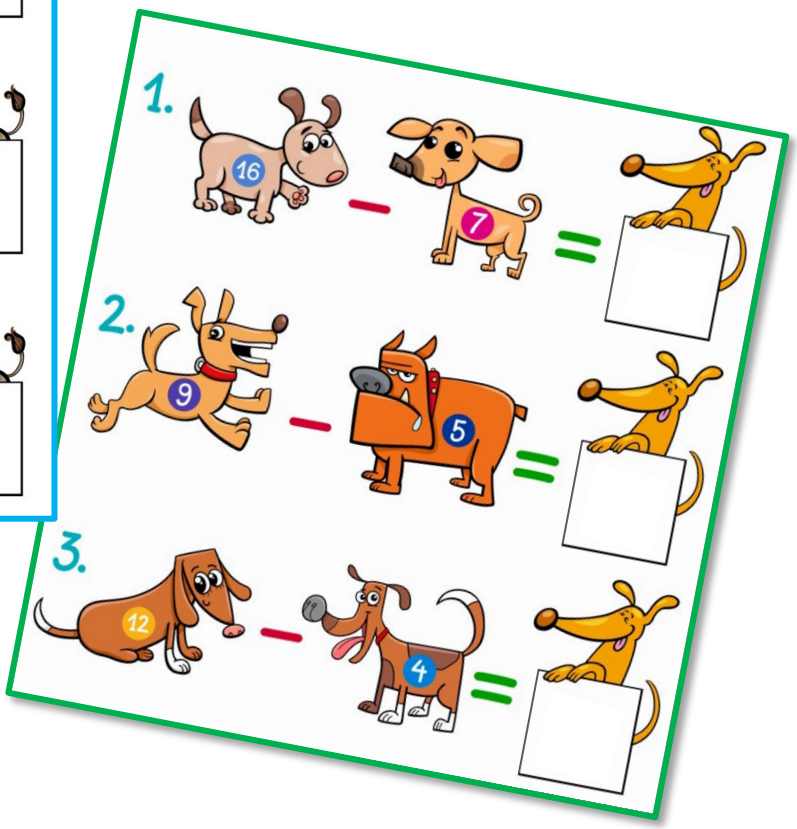

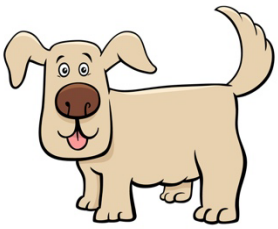

Brug tallene, der står på dyrene.
Udregn stykkerne og skriv resultatet.

REGN
Subtraktion med dyr
MED MATTIP

2020 © mattip.dk

Husk at indberette dette ark til Copydan, hvis du er Copydan-skole.