Mattip om

Subtraktion 5

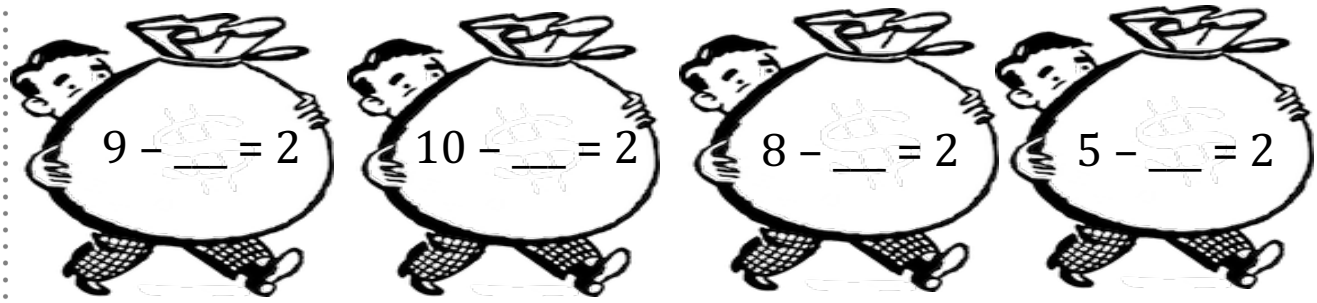

1 Lav minusstykker, der giver resultatet 2.

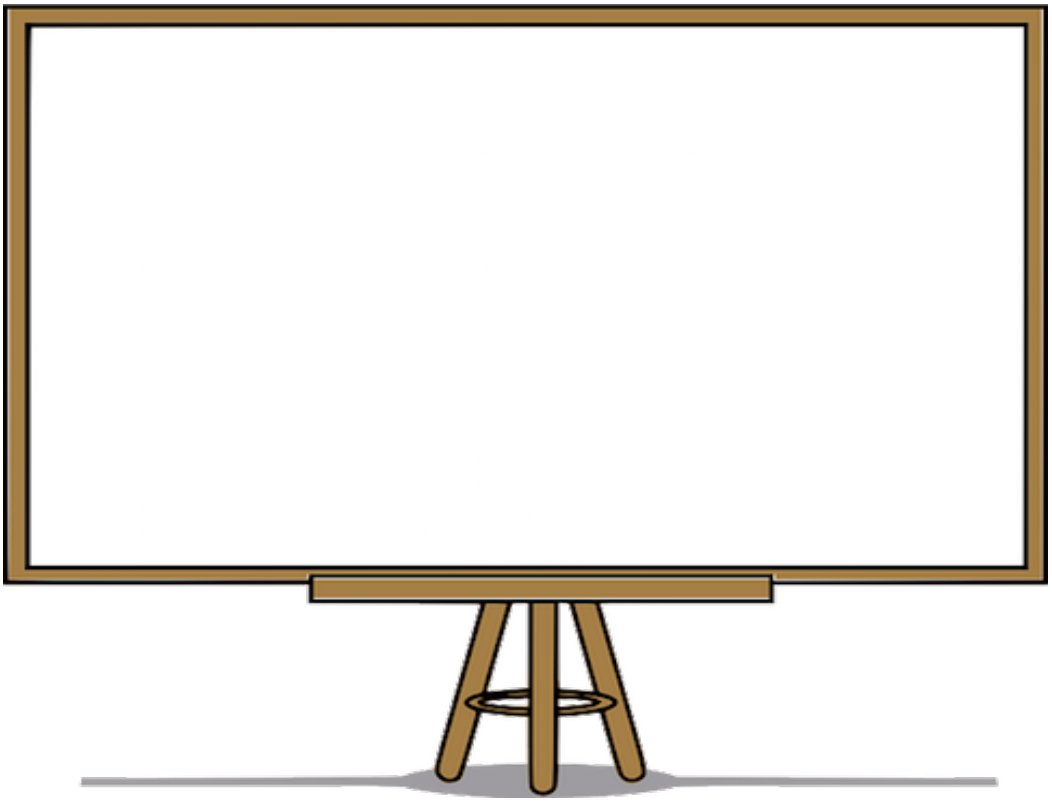

2 Lav 3 minusstykker og 3 plusstykker, der giver 10. Brug tavlen:

3 Hvad får du tilbage, hvis du betaler med 10 kr. og køber:

10 – 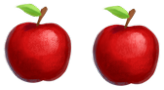 = _____ kr.

10 – 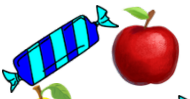 = _____ kr.

10 – 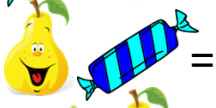 = _____ kr.

10 – 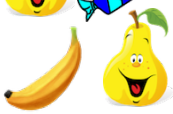 = _____ kr.

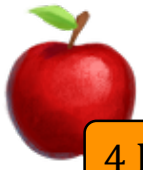
4 kr.

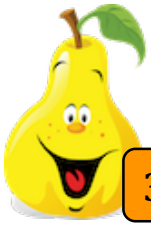
3 kr.

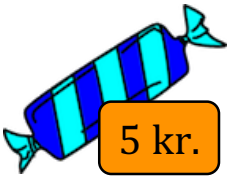
5 kr.

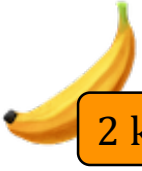
2 kr.

2016 © mattip.dk