Vægtløfteren (2) 1

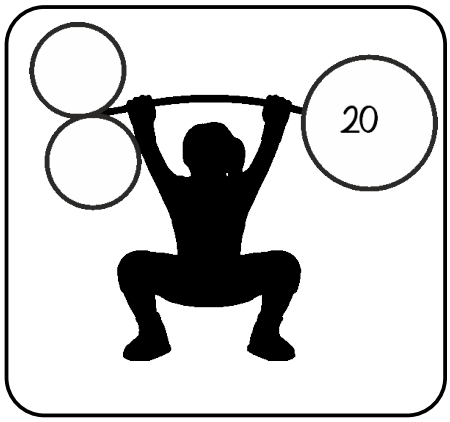

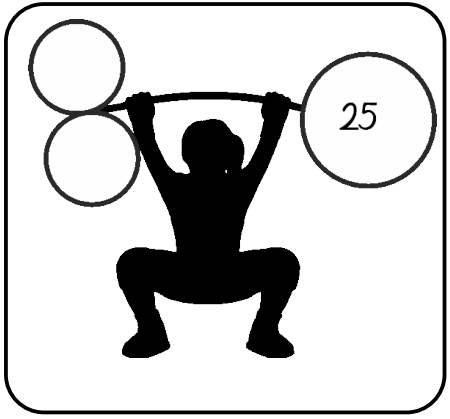

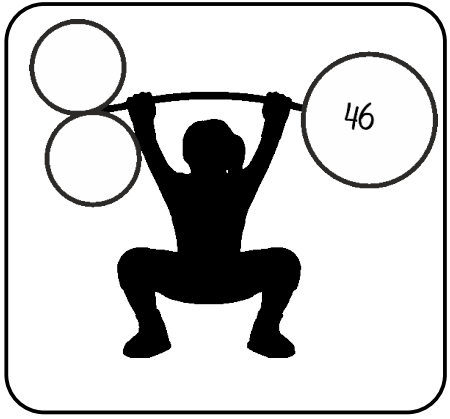

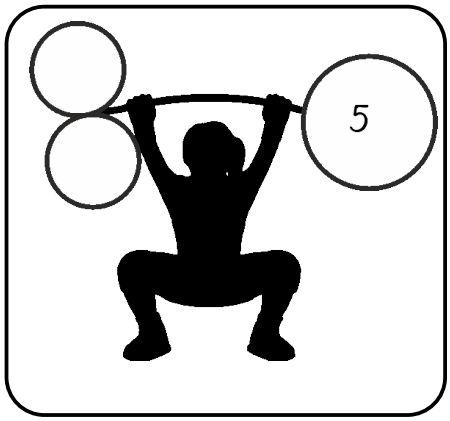

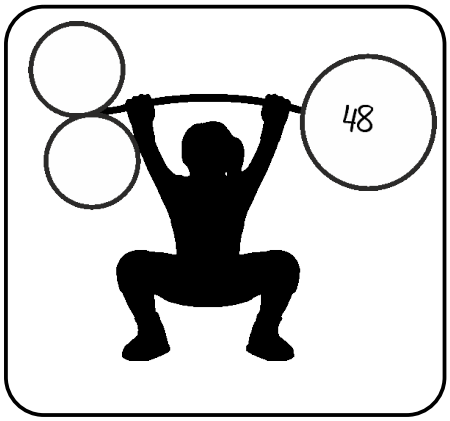

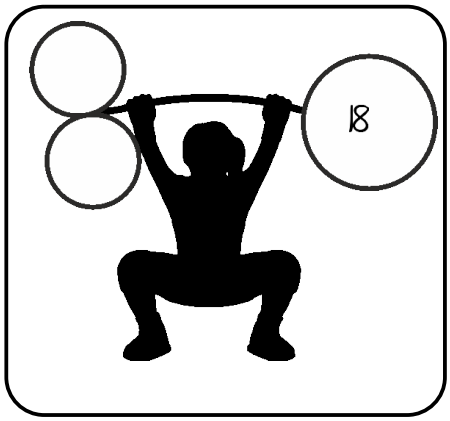

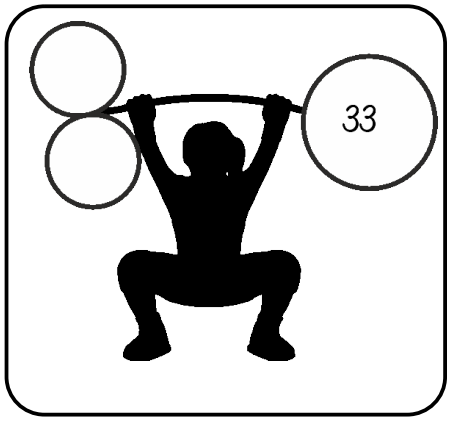

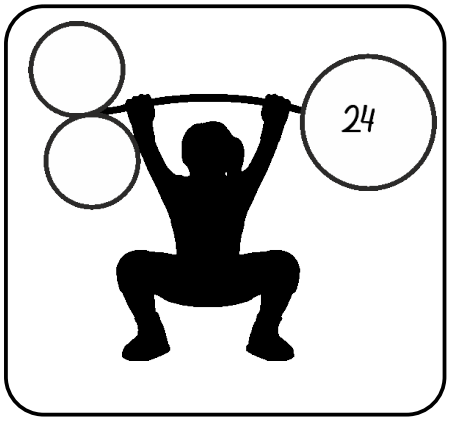

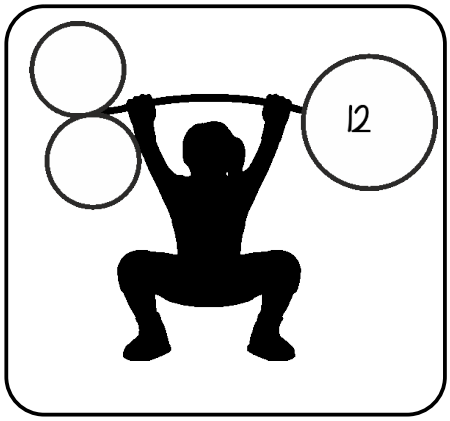

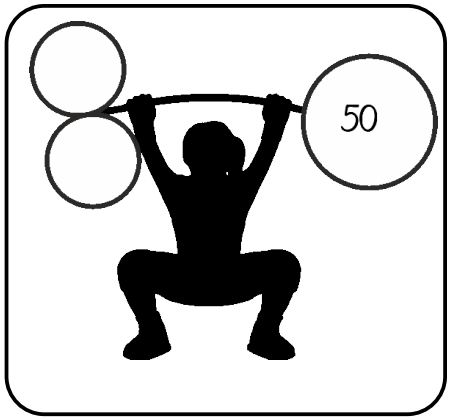

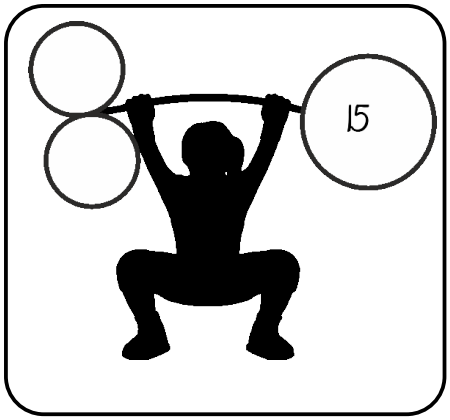

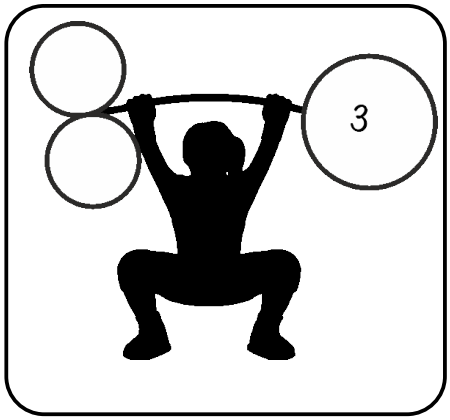

Hvad kan der stå i de tomme kugler, for at der er lige meget på hver side?

2019 © mattip.dk

Husk at indberette dette ark til Copydan, hvis du er Copydan-skole

Vægtløfteren (2) 2

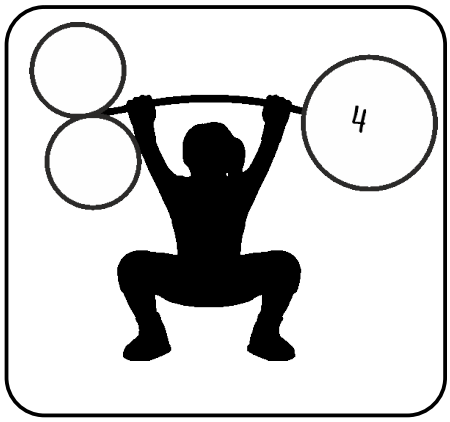

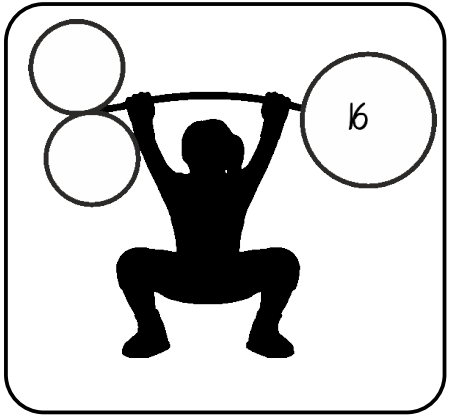

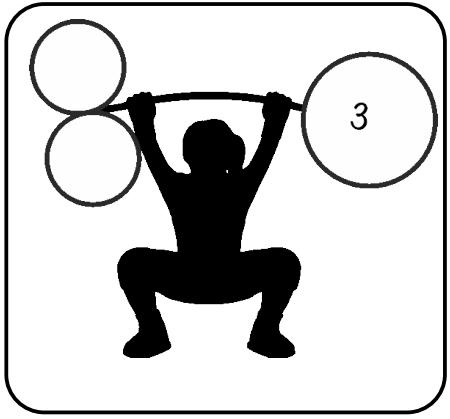

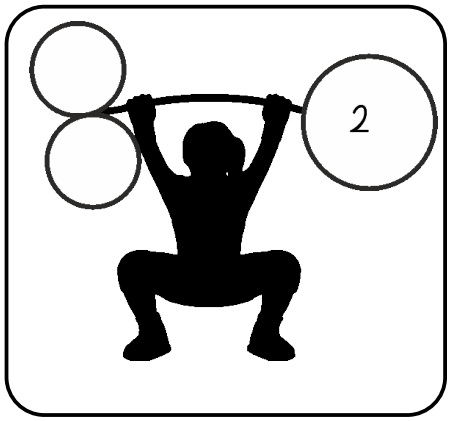

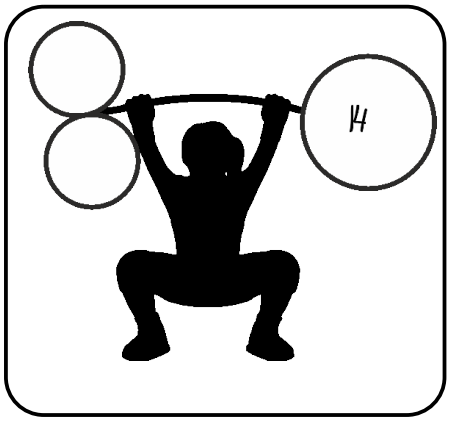

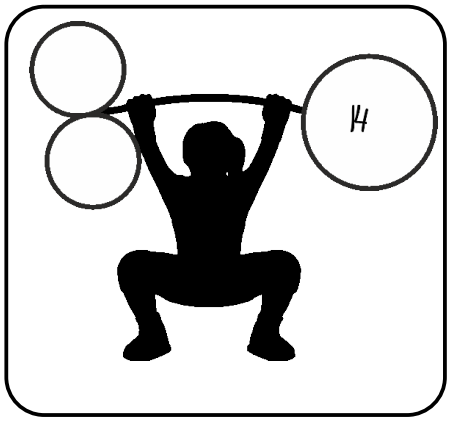

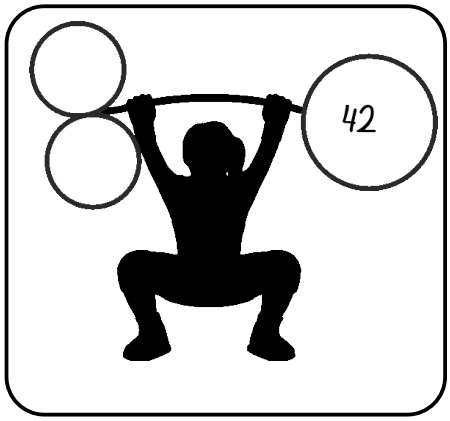

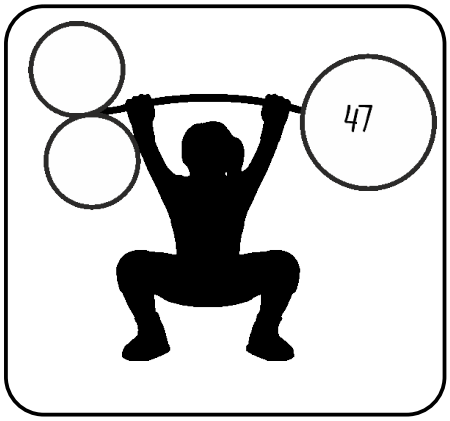

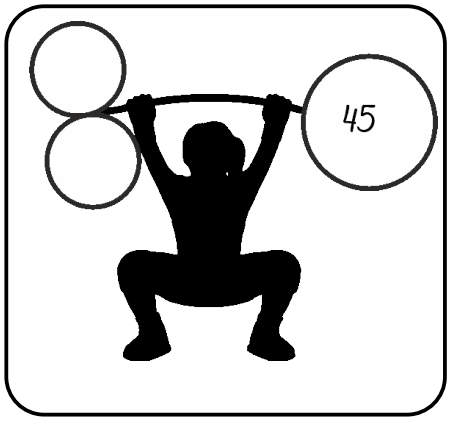

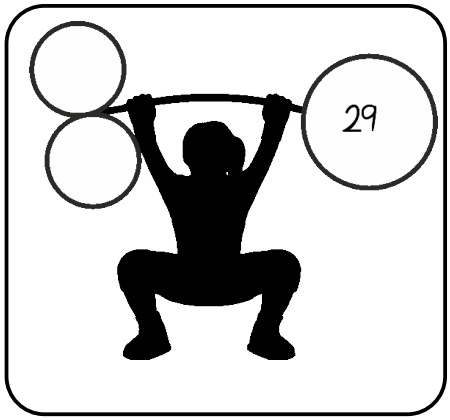

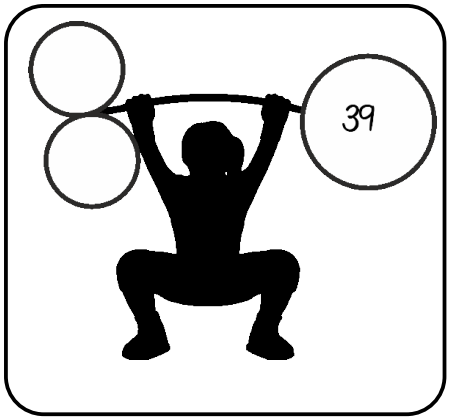

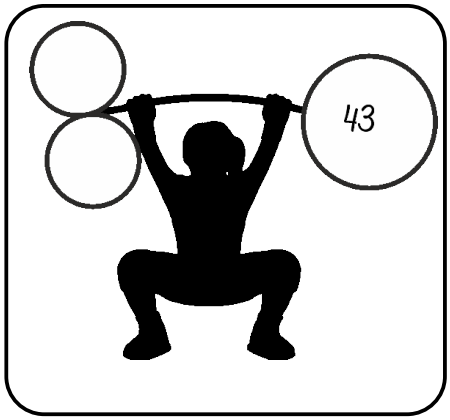

Hvad kan der stå i de tomme kugler, for at der er lige meget på hver side?

2019 © mattip.dk

Husk at indberette dette ark til Copydan, hvis du er Copydan-skole

Vægtløfteren (2) 3

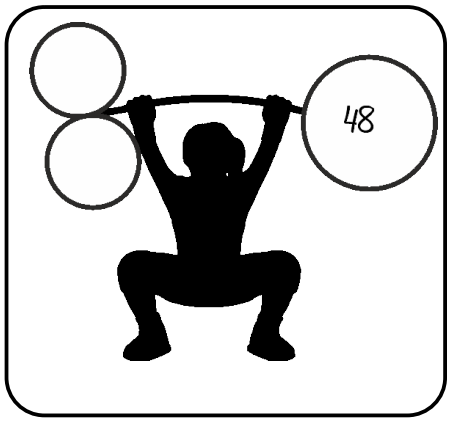

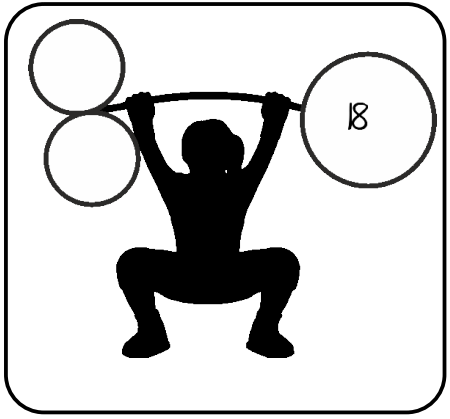

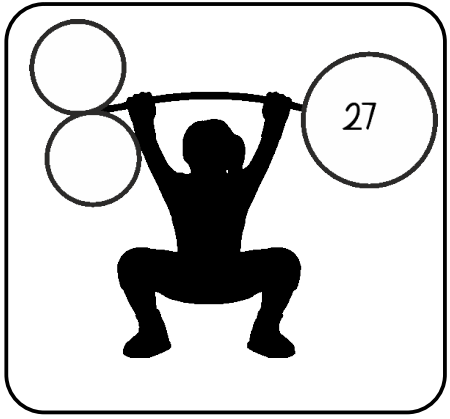

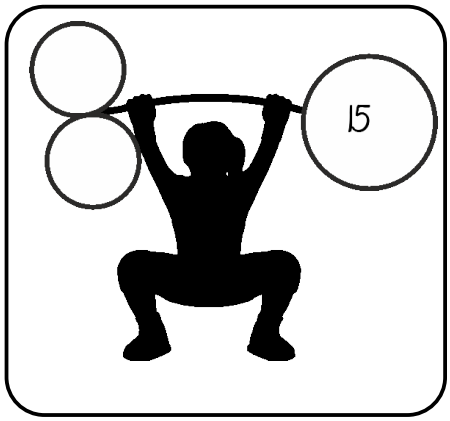

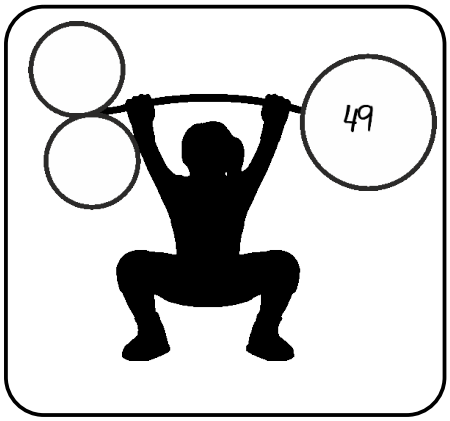

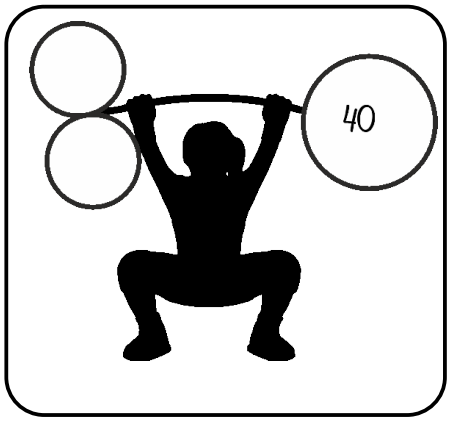

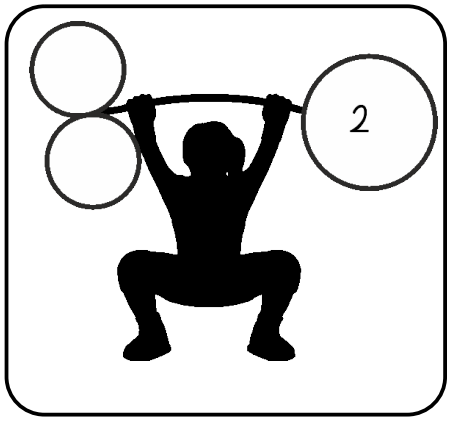

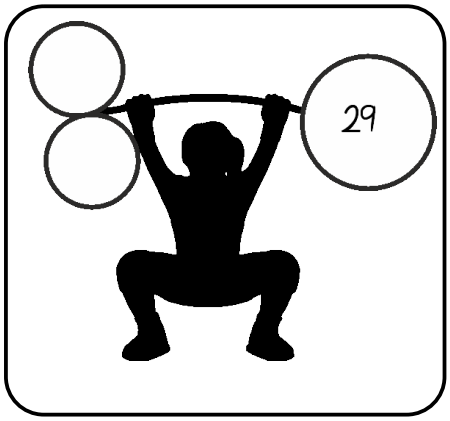

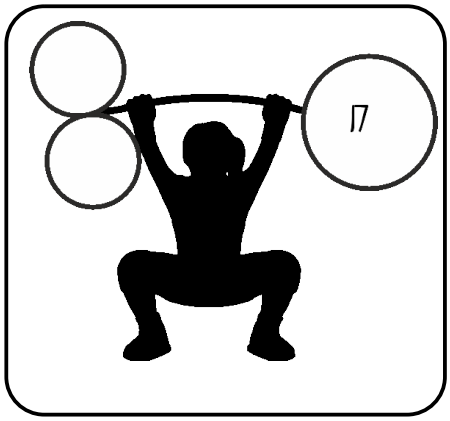

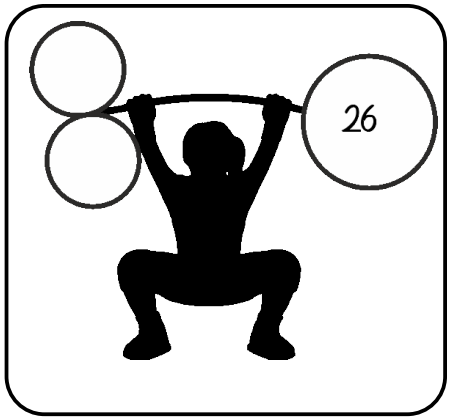

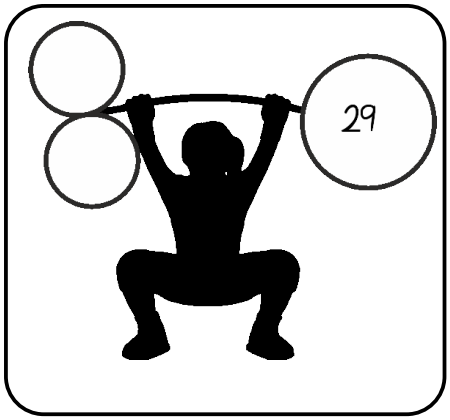

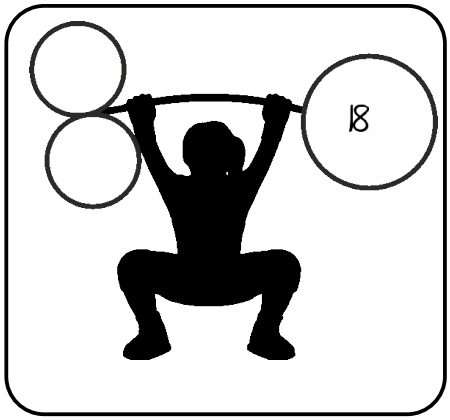

Hvad kan der stå i de tomme kugler, for at der er lige meget på hver side?

2019 © mattip.dk

Husk at indberette dette ark til Copydan, hvis du er Copydan-skole

Vægtløfteren (2) 4

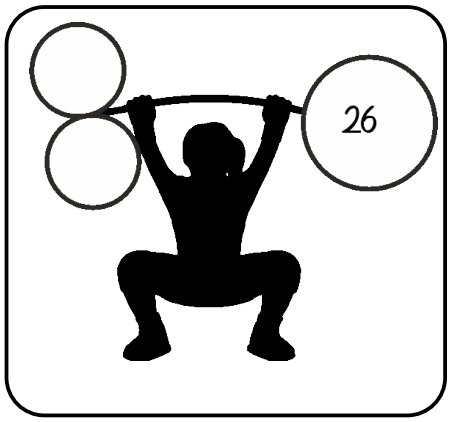

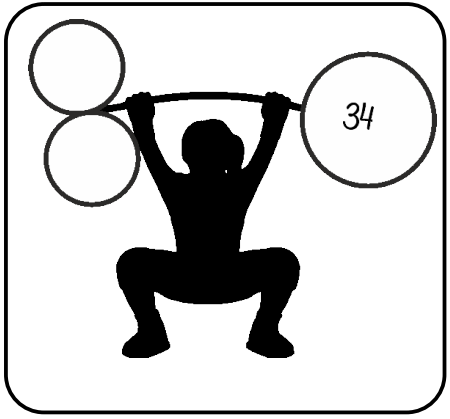

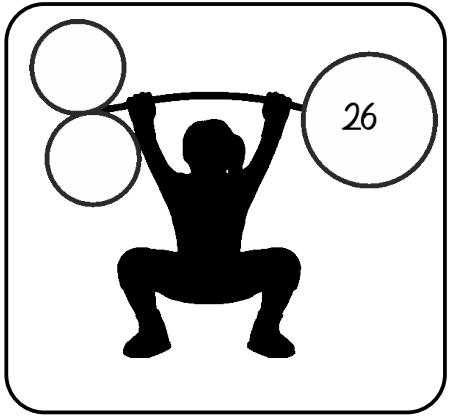

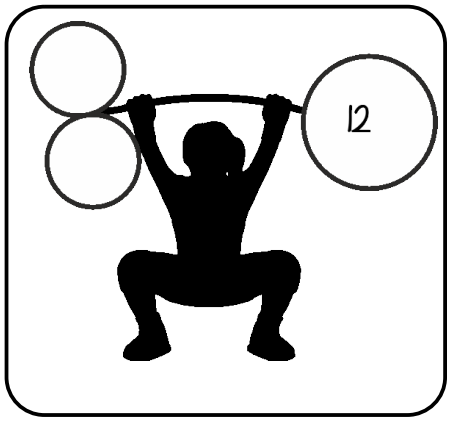

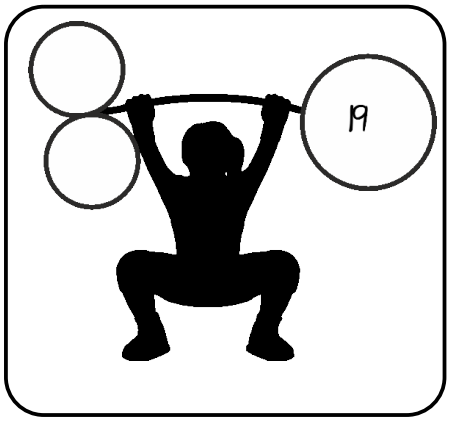

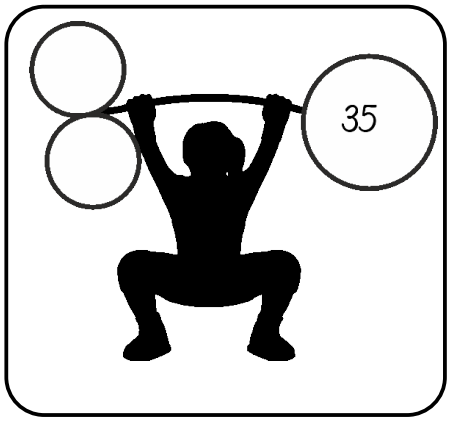

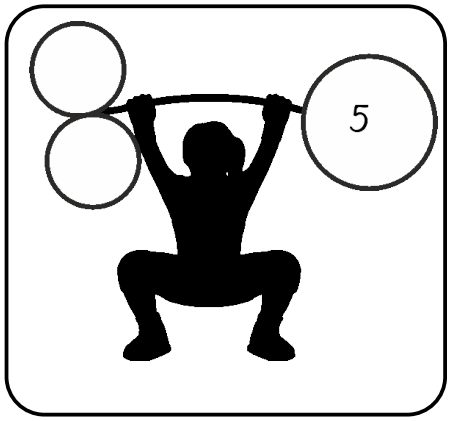

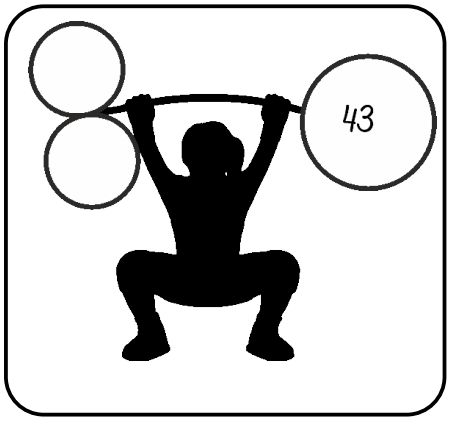

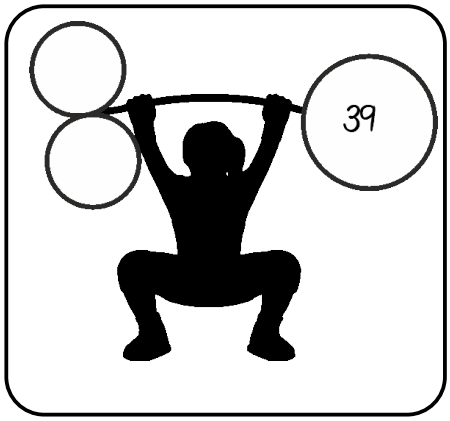

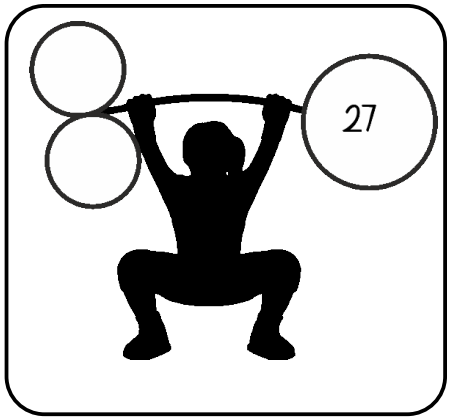

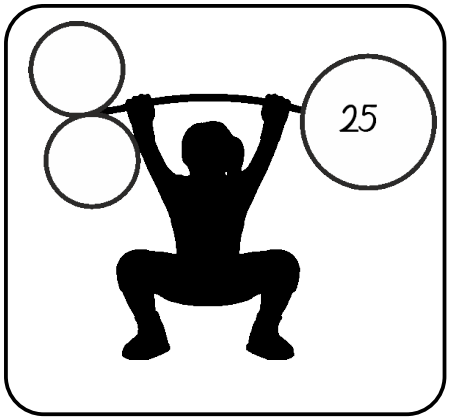

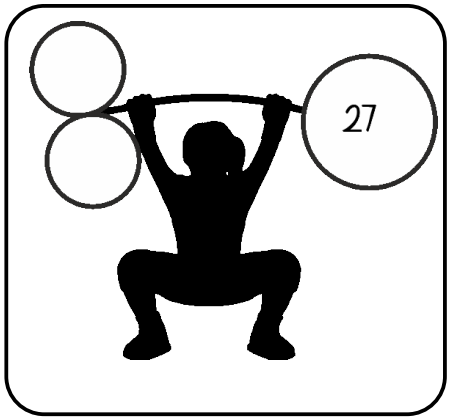

Hvad kan der stå i de tomme kugler, for at der er lige meget på hver side?

2019 © mattip.dk

Husk at indberette dette ark til Copydan, hvis du er Copydan-skole

Vægtløfteren (2) 5

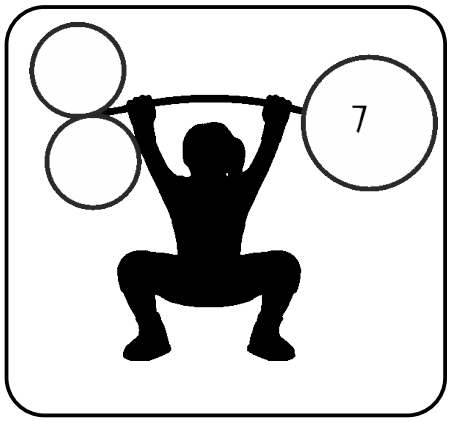

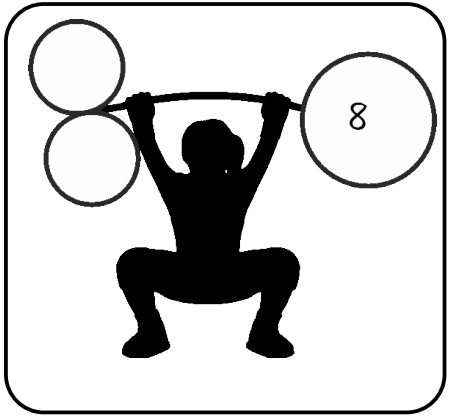

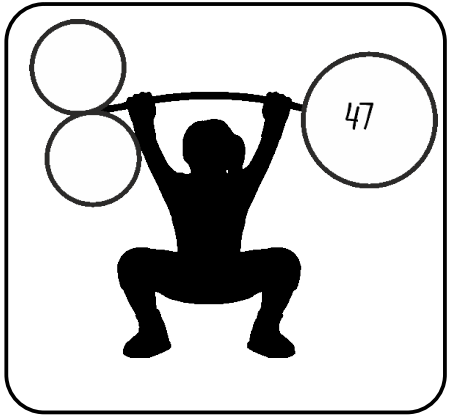

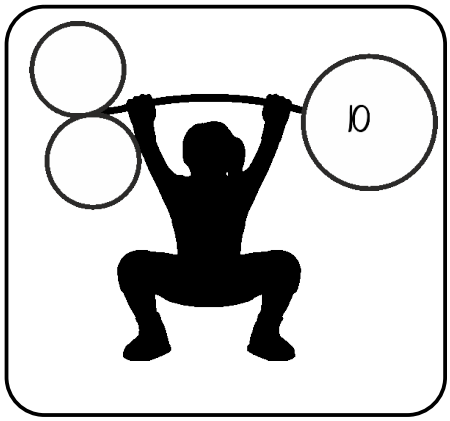

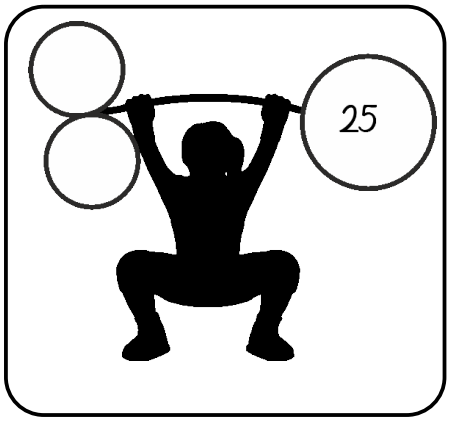

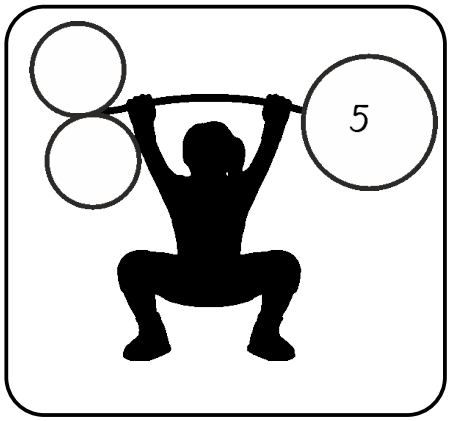

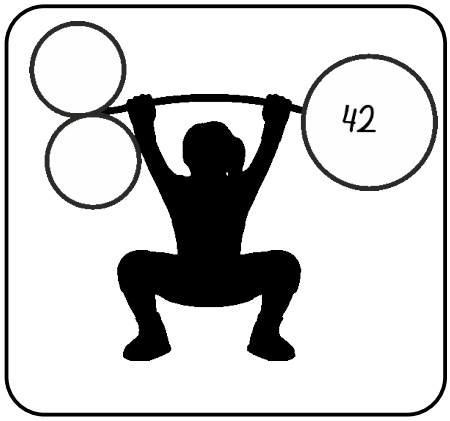

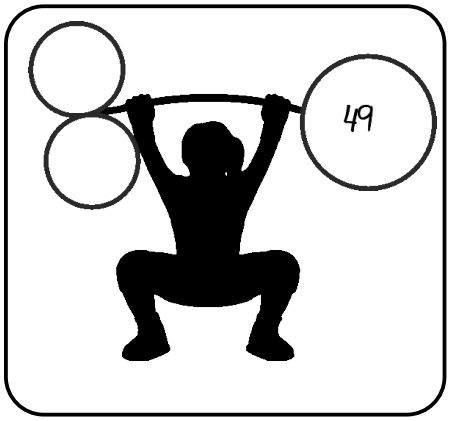

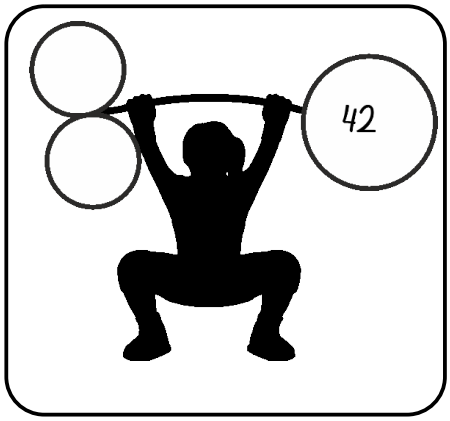

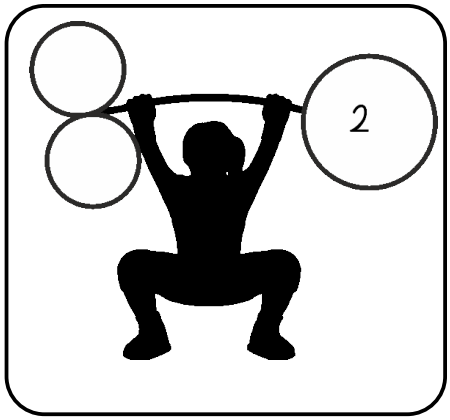

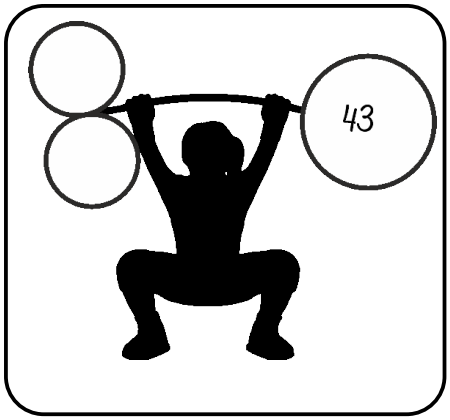

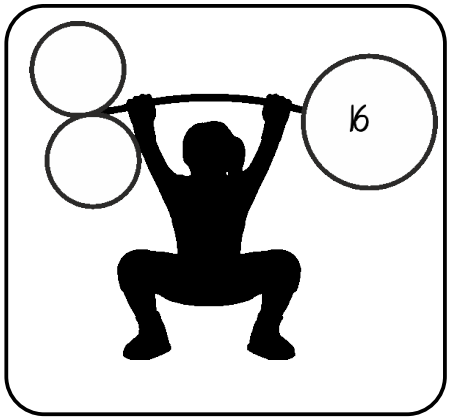

Hvad kan der stå i de tomme kugler, for at der er lige meget på hver side?

2019 © mattip.dk

Husk at indberette dette ark til Copydan, hvis du er Copydan-skole