Vægtløfteren (3) 1

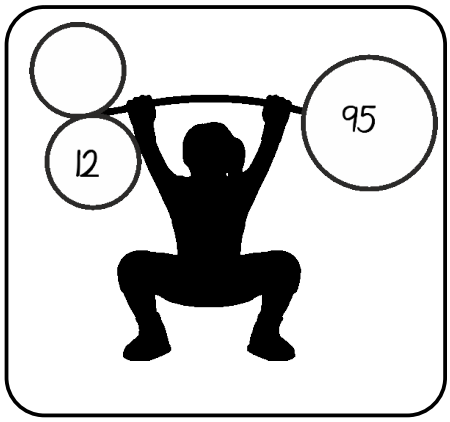

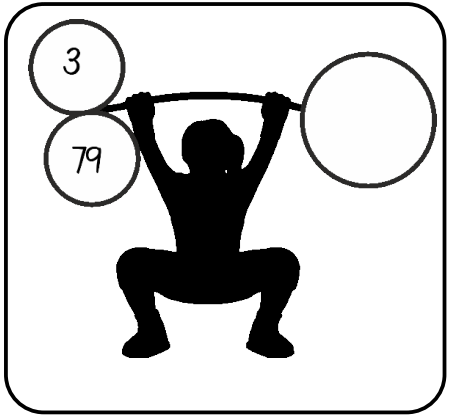

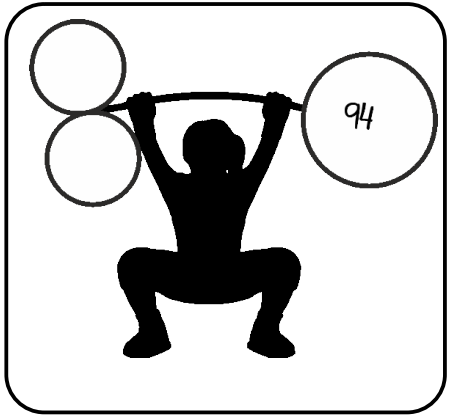

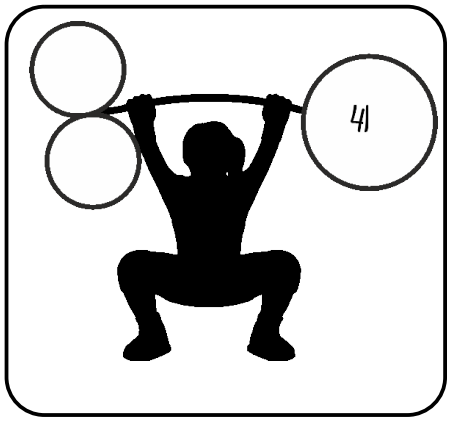

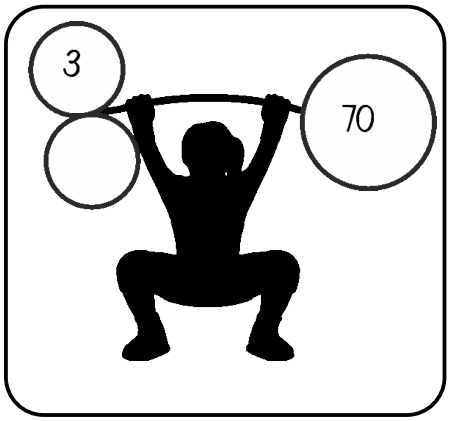

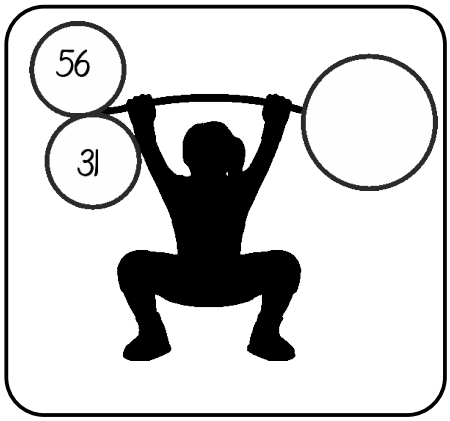

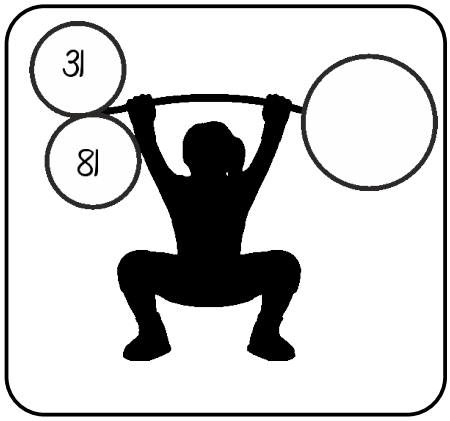

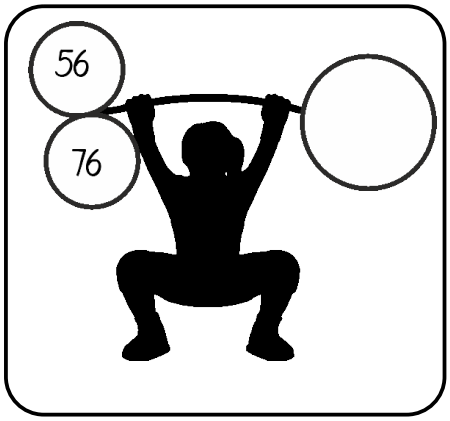

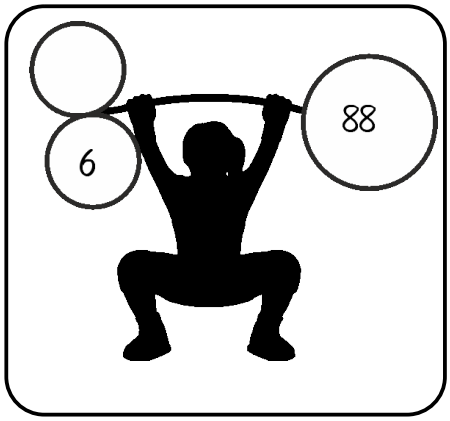

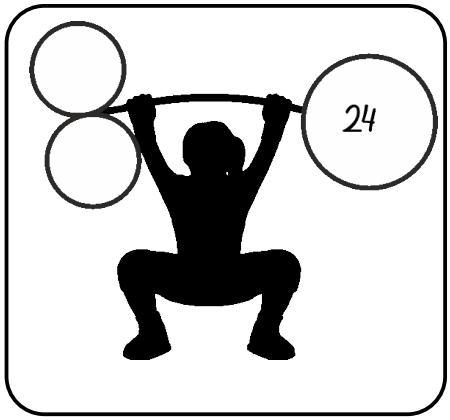

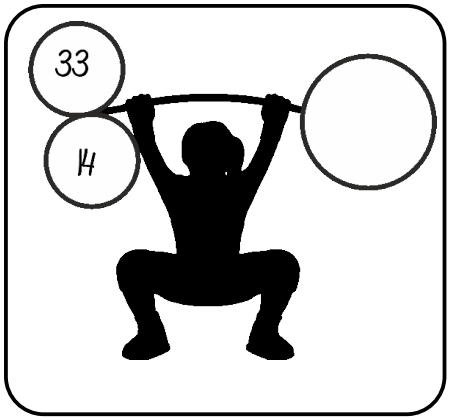

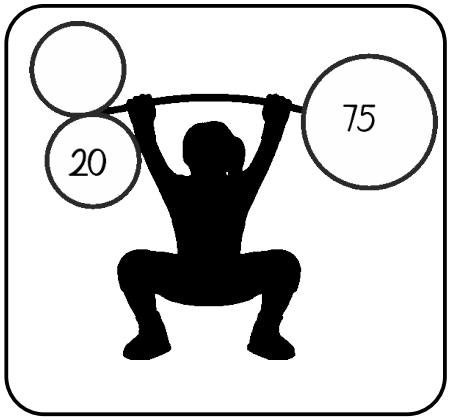

Hvad kan der stå i den/de tomme kugle(r), for at der er lige meget på hver side?

2019 © mattip.dk

Husk at indberette dette ark til Copydan, hvis du er Copydan-skole

Vægtløfteren (3) 2

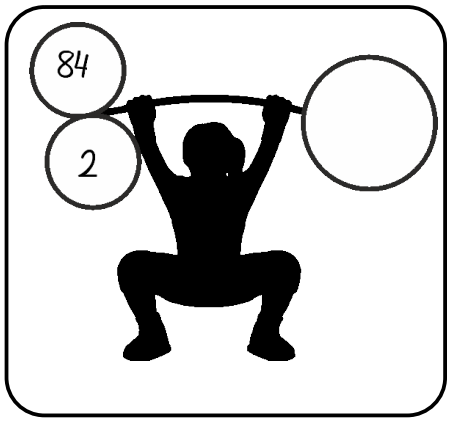

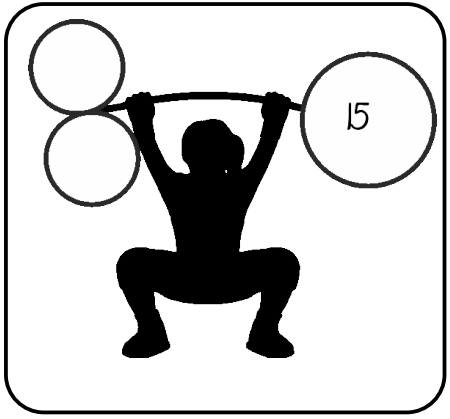

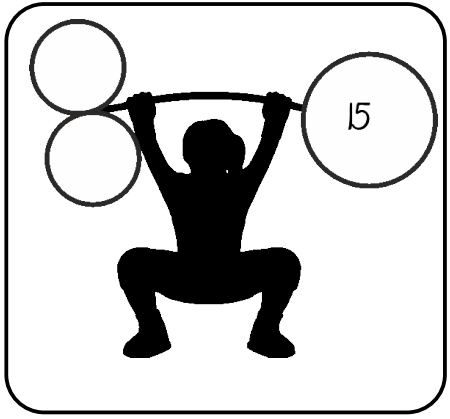

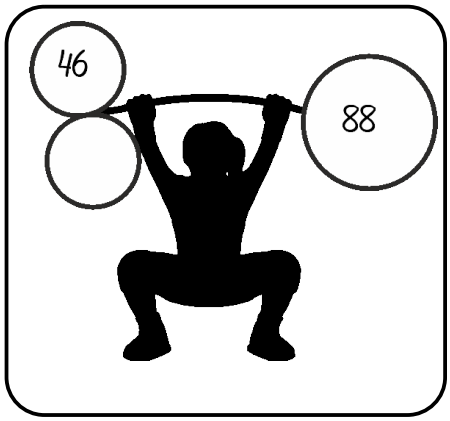

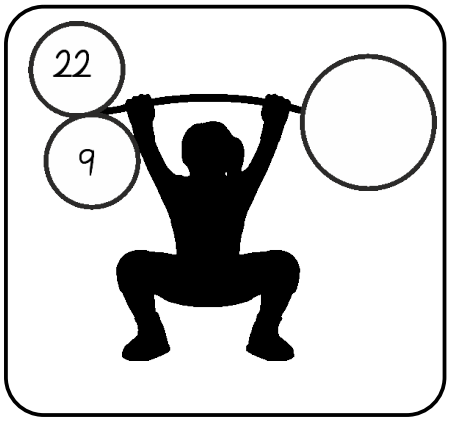

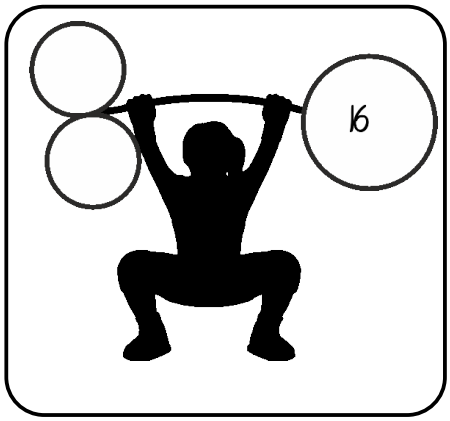

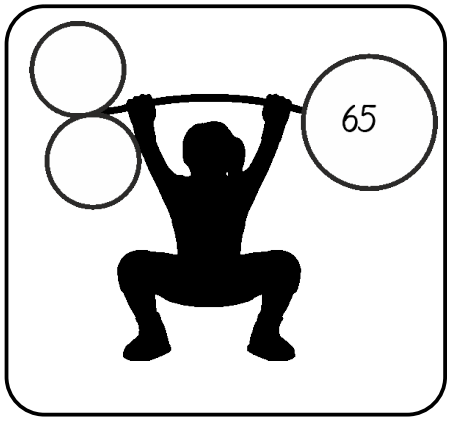

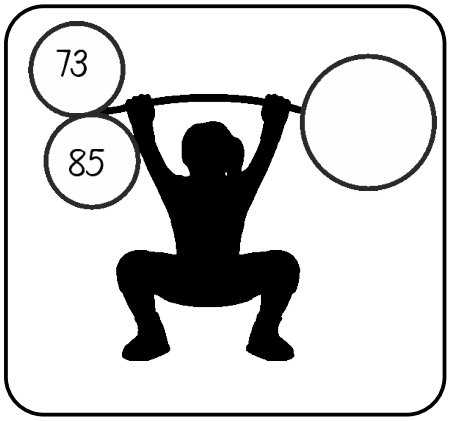

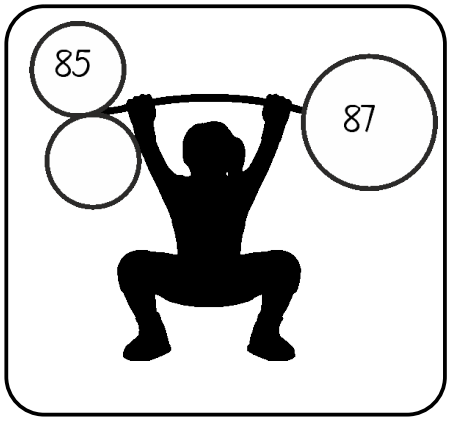

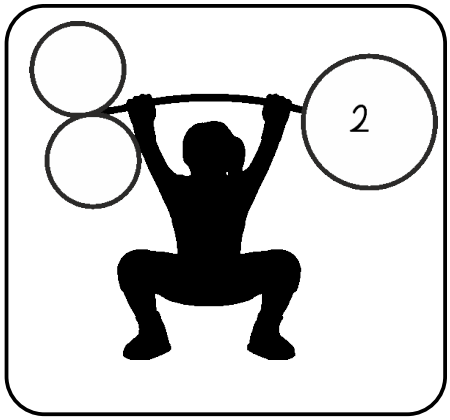

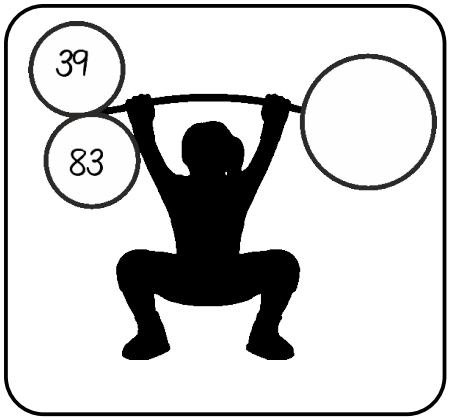

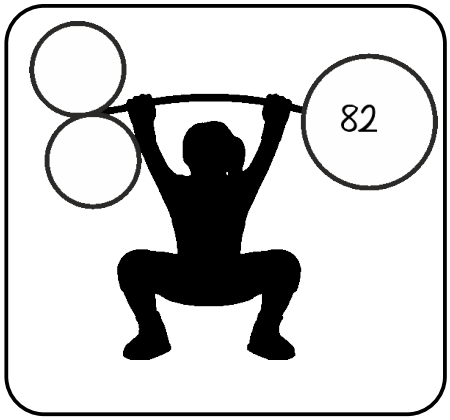

Hvad kan der stå i den/de tomme kugle(r), for at der er lige meget på hver side?

2019 © mattip.dk

Husk at indberette dette ark til Copydan, hvis du er Copydan-skole

Vægtløfteren (3) 3

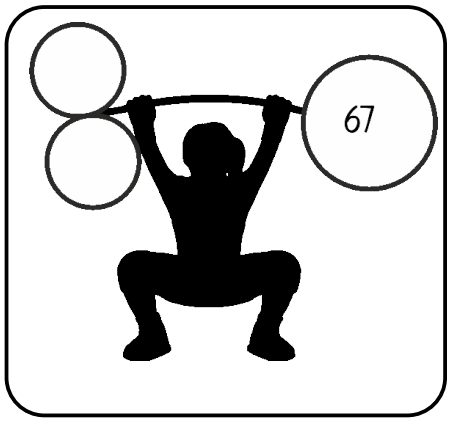

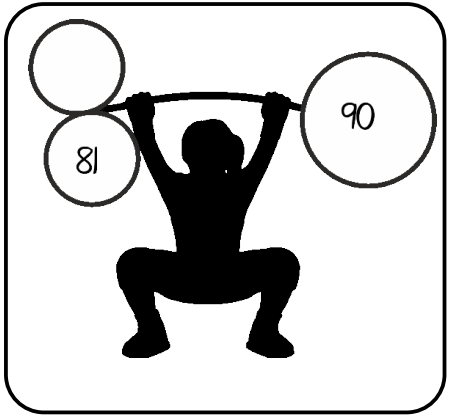

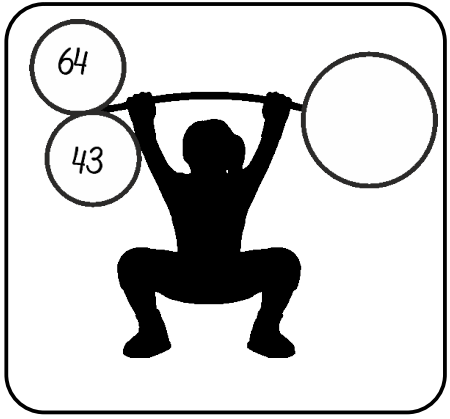

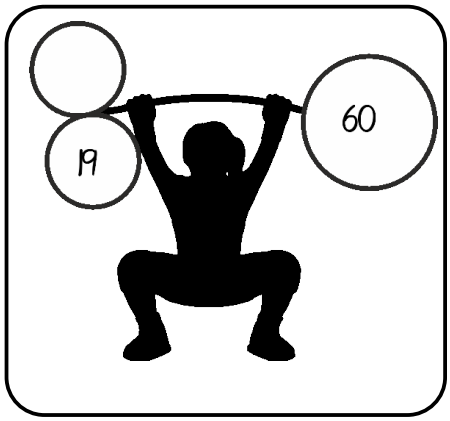

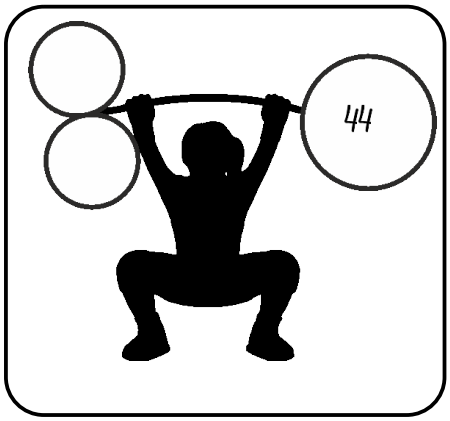

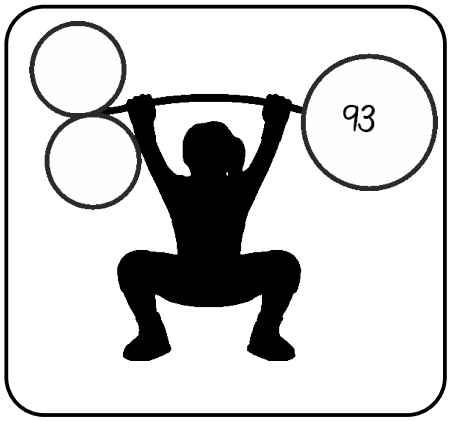

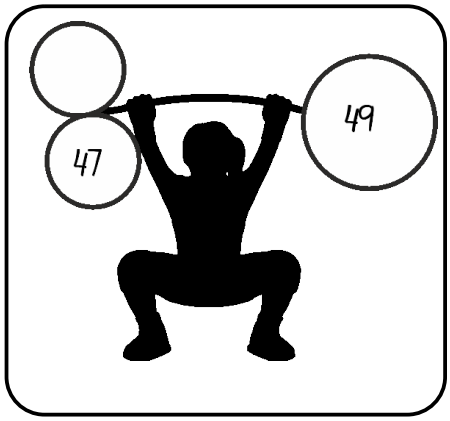

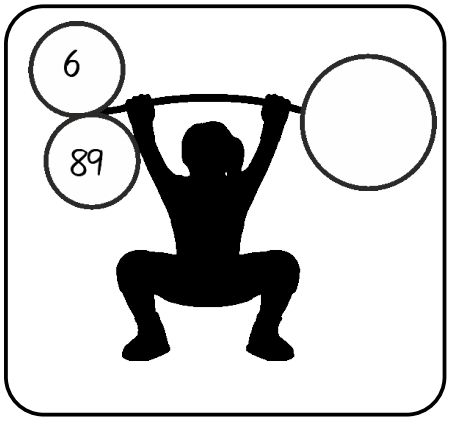

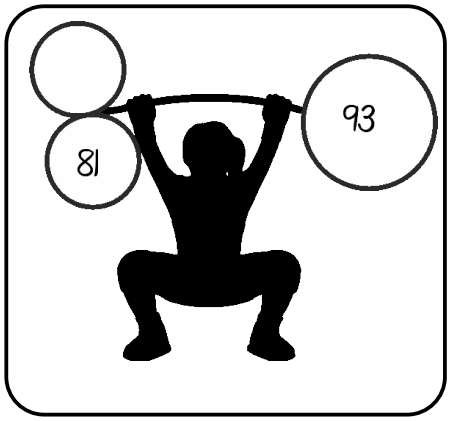

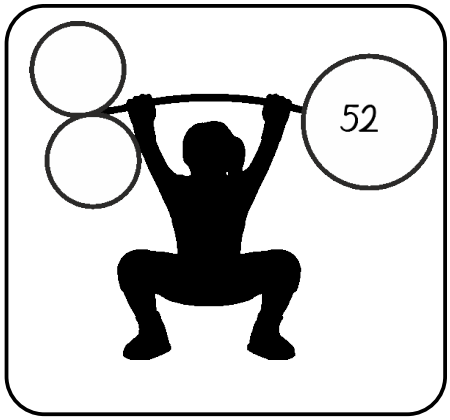

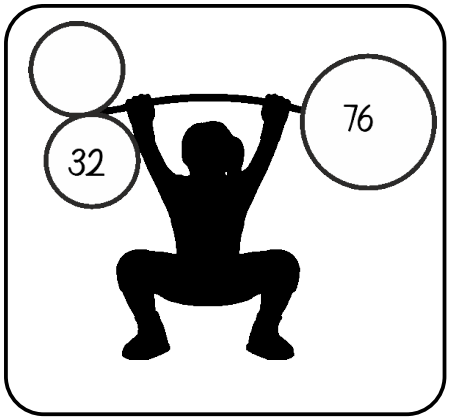

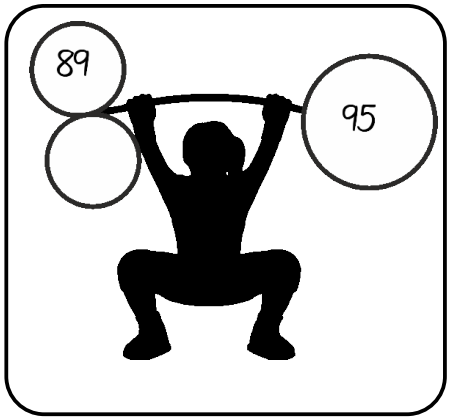

Hvad kan der stå i den/de tomme kugle(r), for at der er lige meget på hver side?

2019 © mattip.dk

Husk at indberette dette ark til Copydan, hvis du er Copydan-skole

Vægtløfteren (3) 4

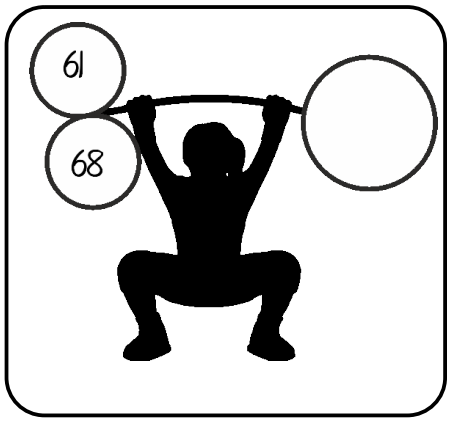

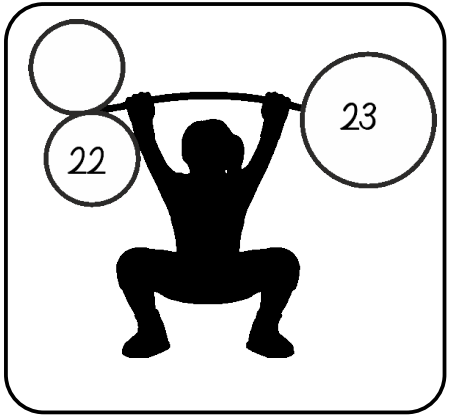

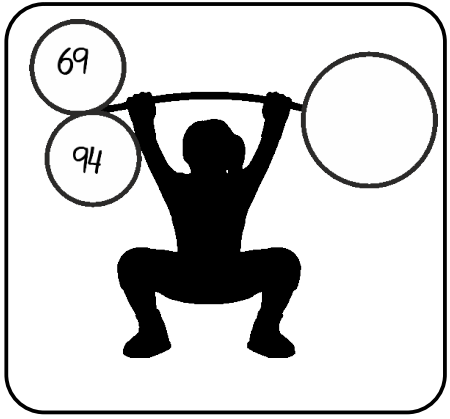

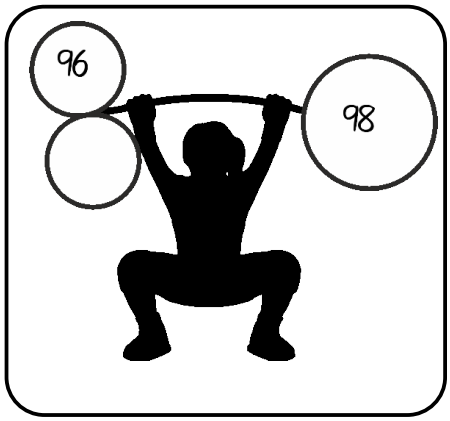

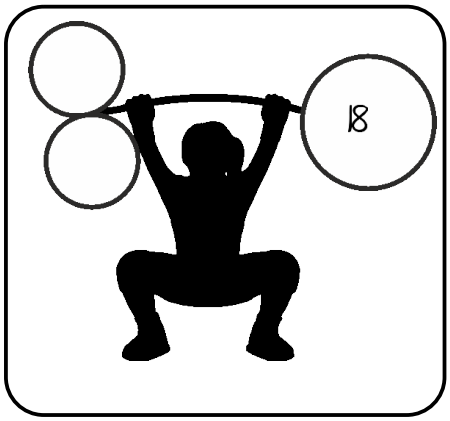

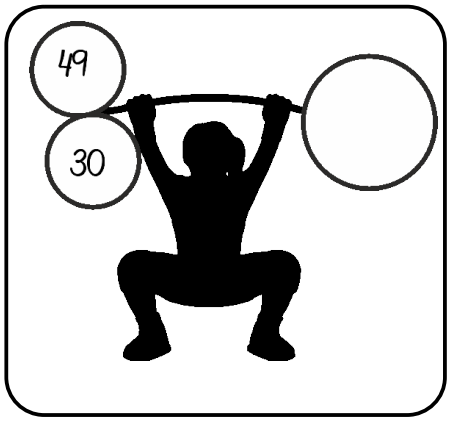

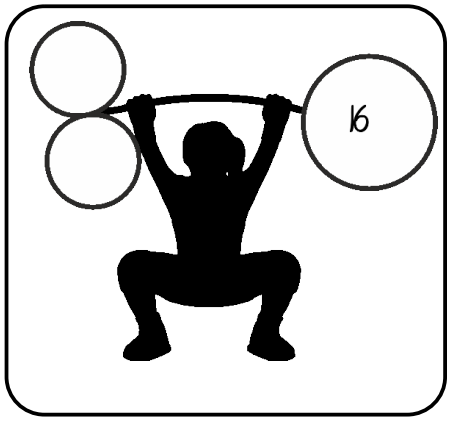

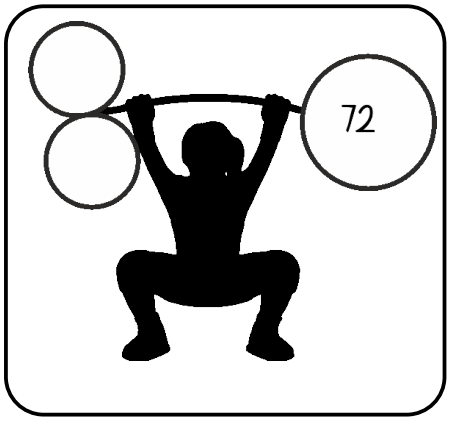

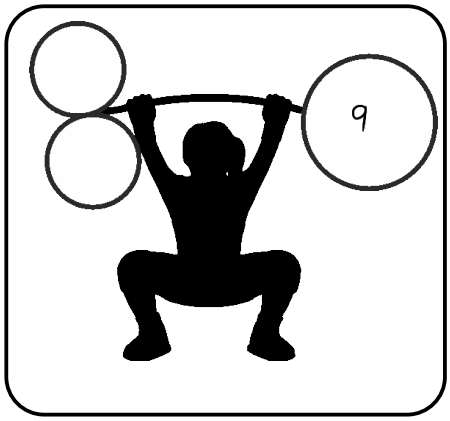

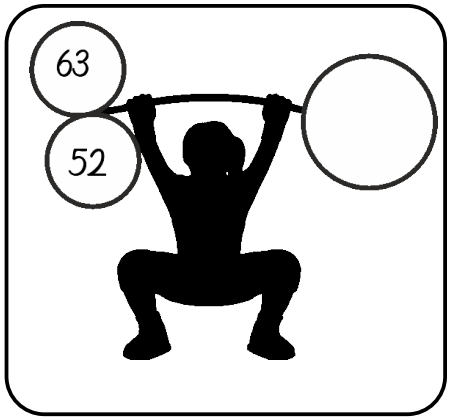

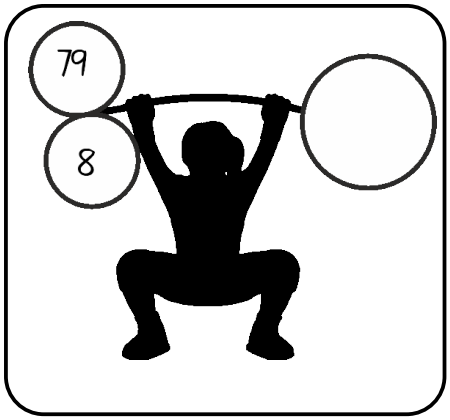

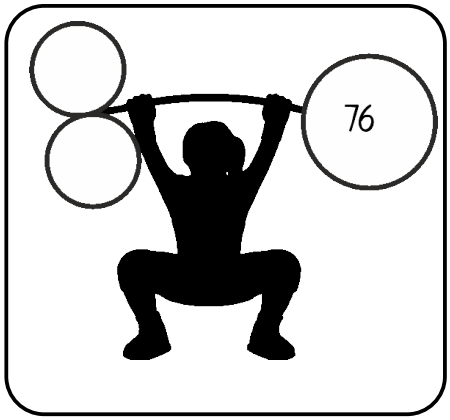

Hvad kan der stå i den/de tomme kugle(r), for at der er lige meget på hver side?

2019 © mattip.dk

Husk at indberette dette ark til Copydan, hvis du er Copydan-skole

Vægtløfteren (3) 5

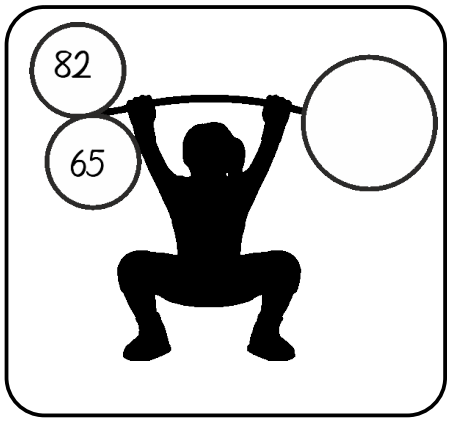

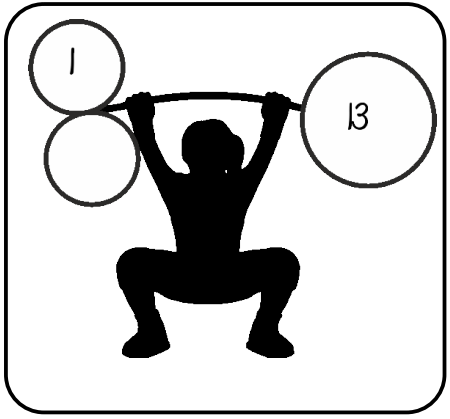

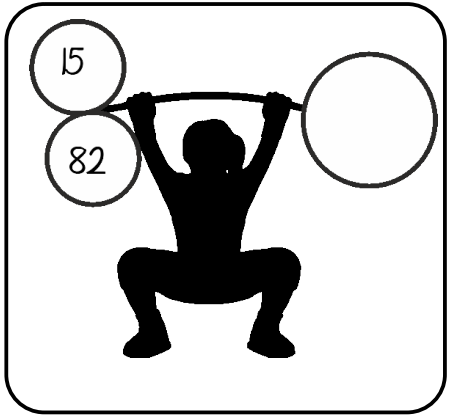

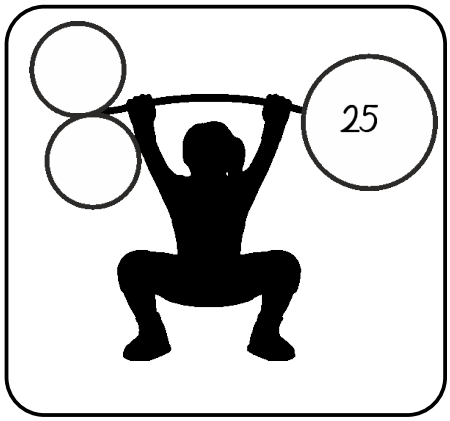

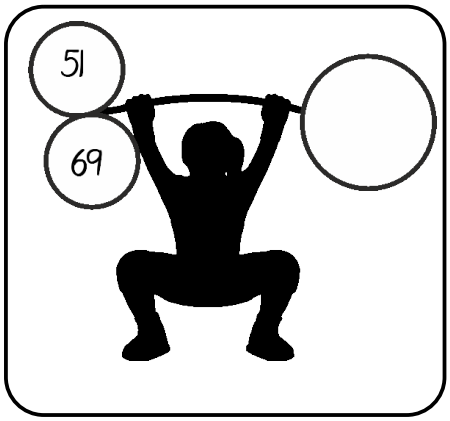

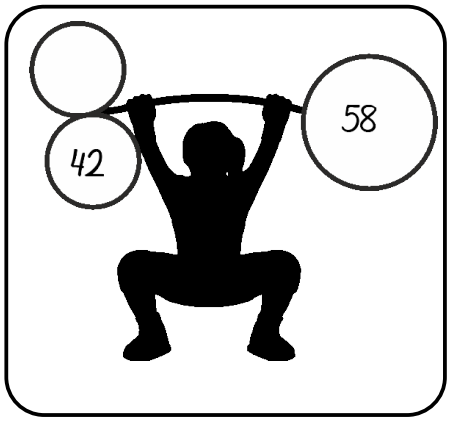

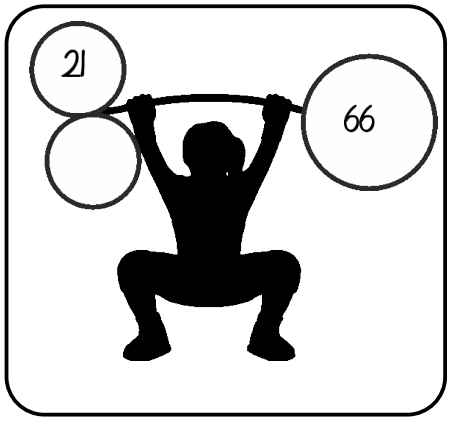

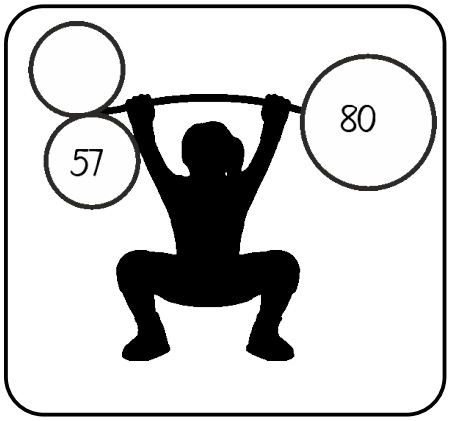

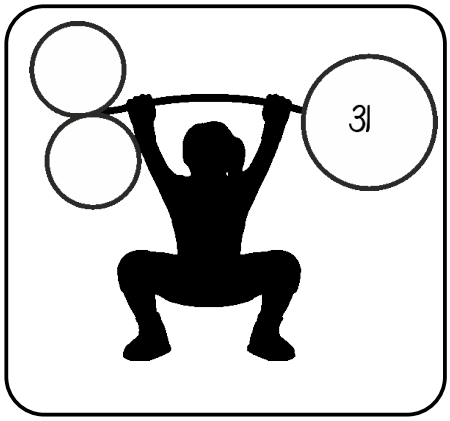

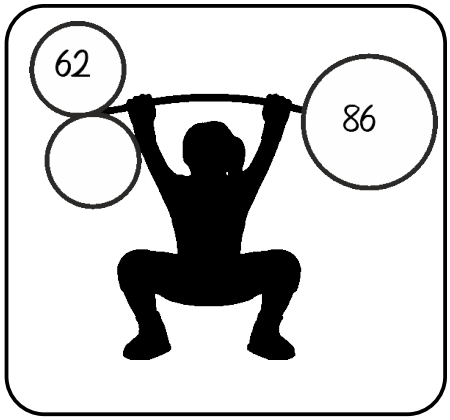

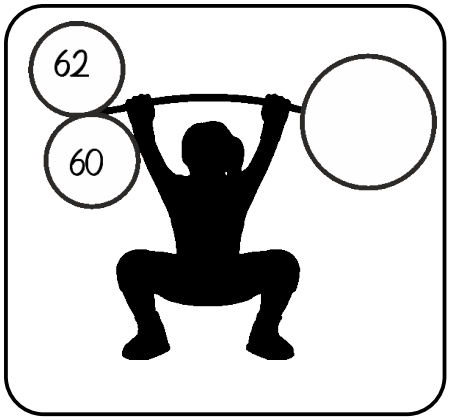

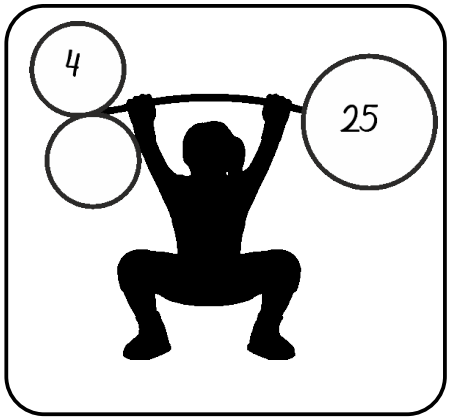

Hvad kan der stå i den/de tomme kugle(r), for at der er lige meget på hver side?

2019 © mattip.dk

Husk at indberette dette ark til Copydan, hvis du er Copydan-skole