Vægtløfteren (0) 1

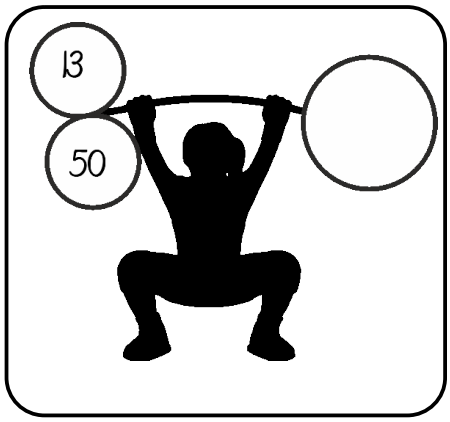

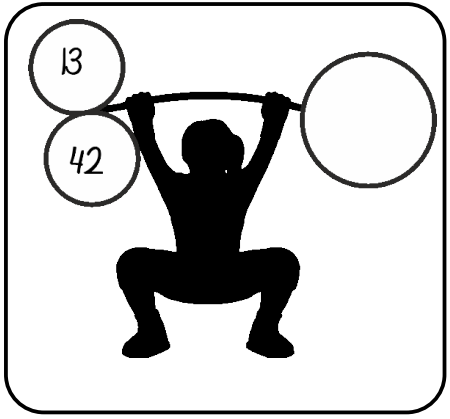

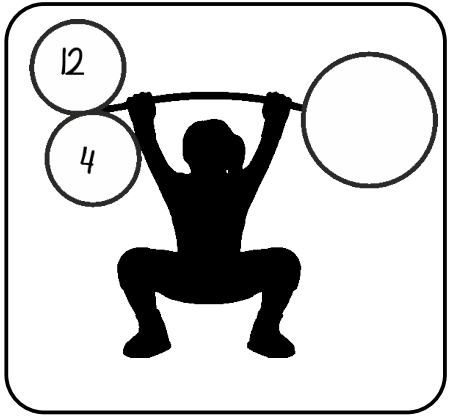

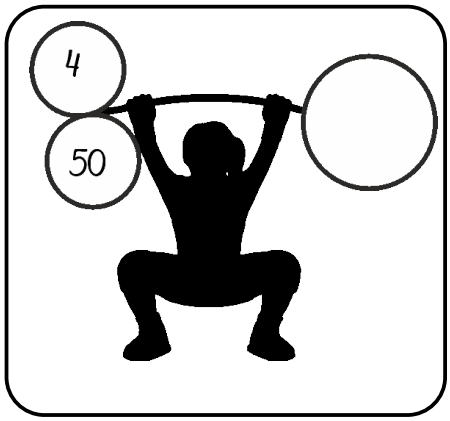

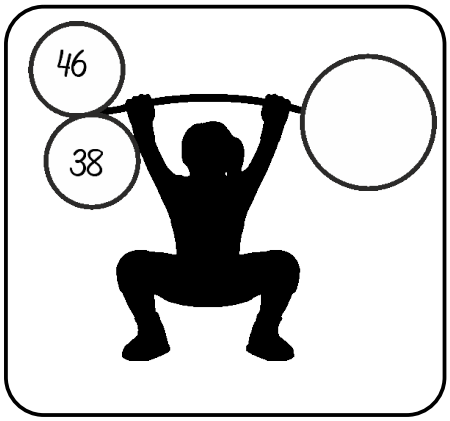

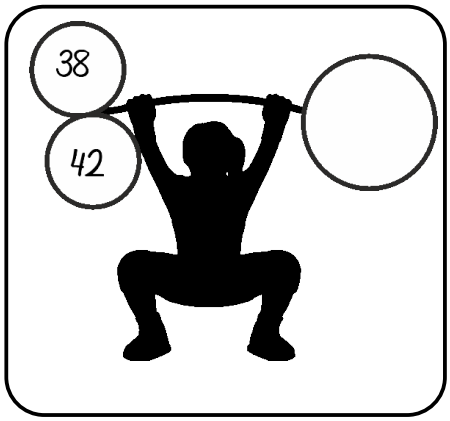

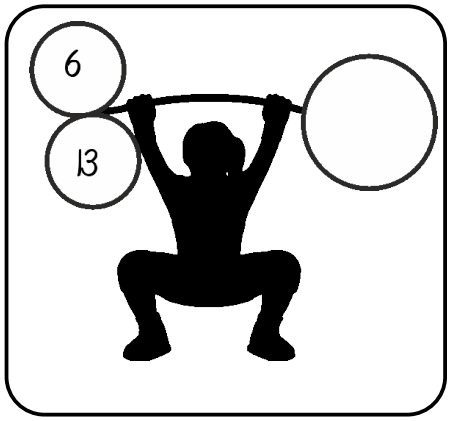

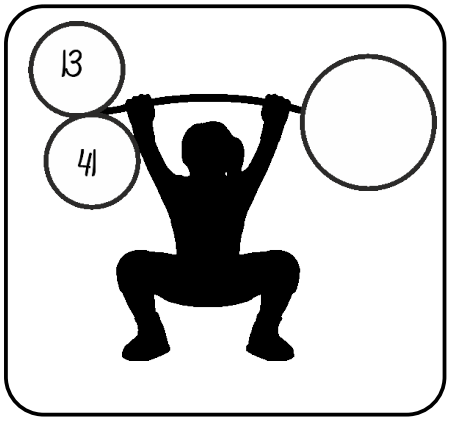

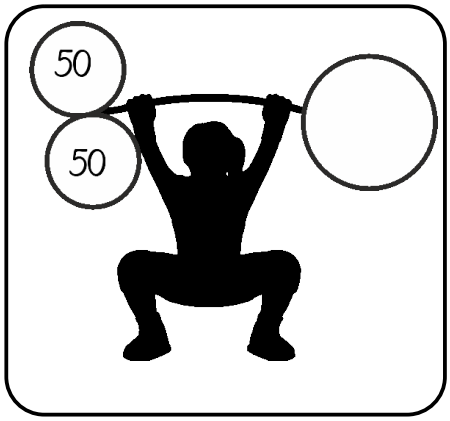

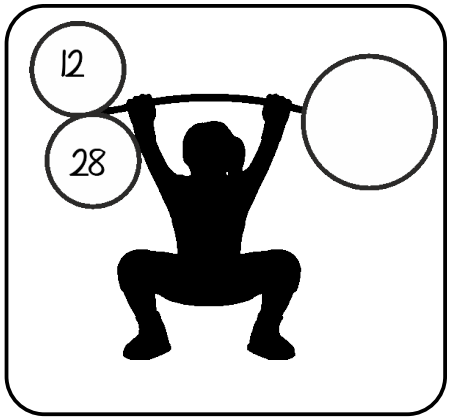

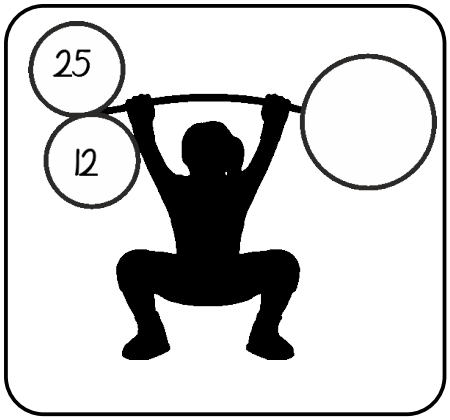

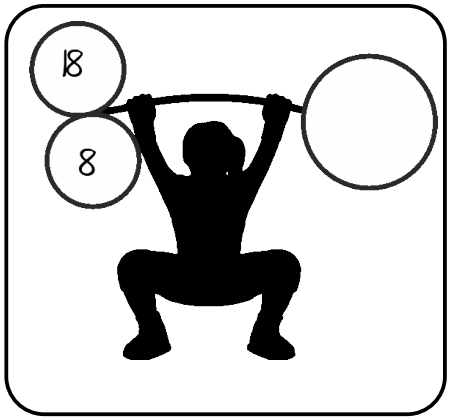

Hvad skal der stå i den tomme kugle, for at der er lige meget på hver side?

2019 © mattip.dk

Husk at indberette dette ark til Copydan, hvis du er Copydan-skole

Vægtløfteren (0) 2

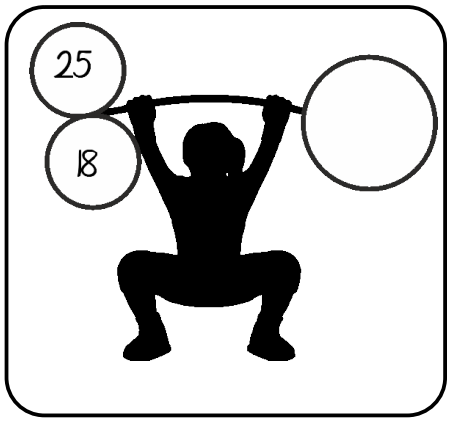

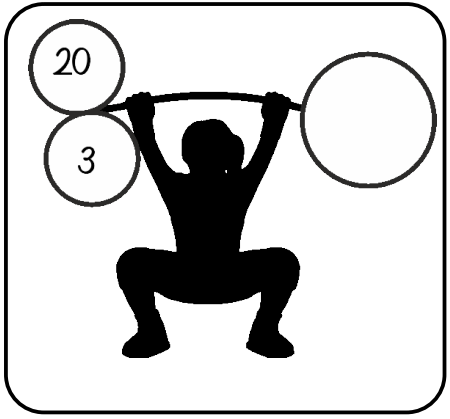

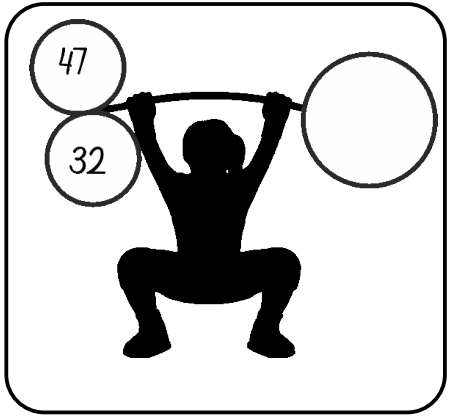

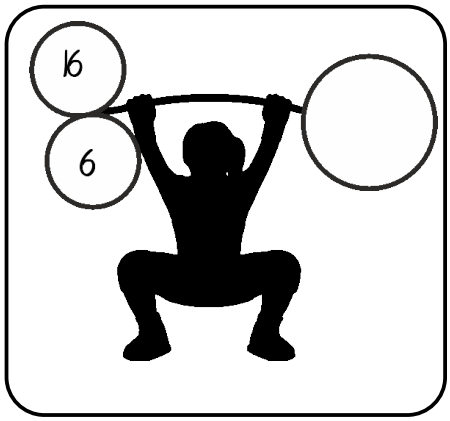

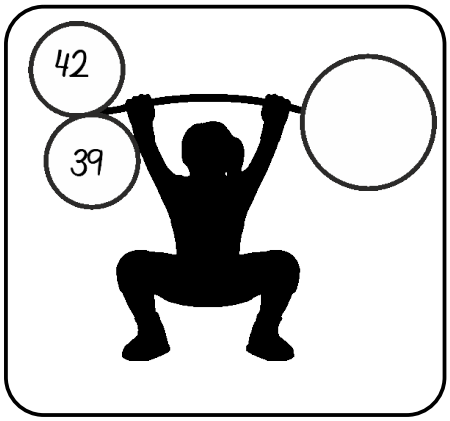

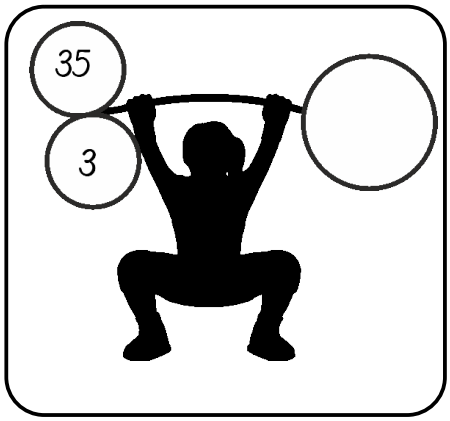

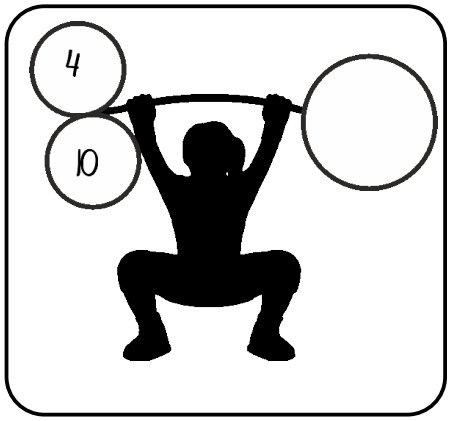

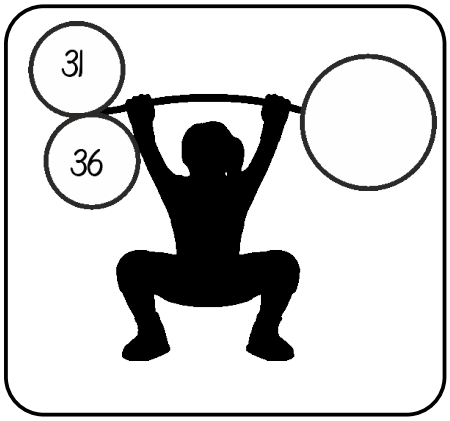

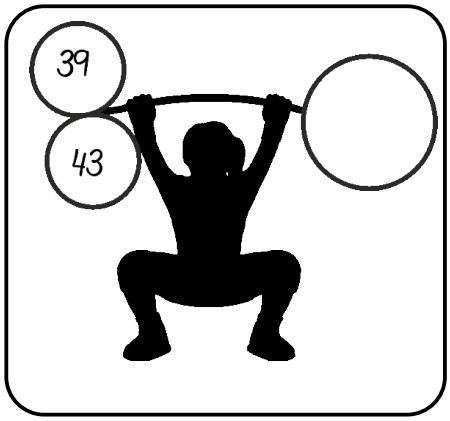

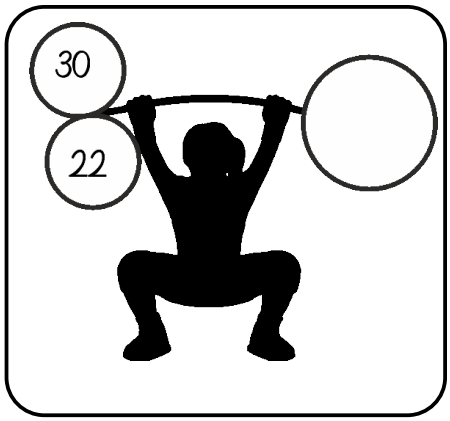

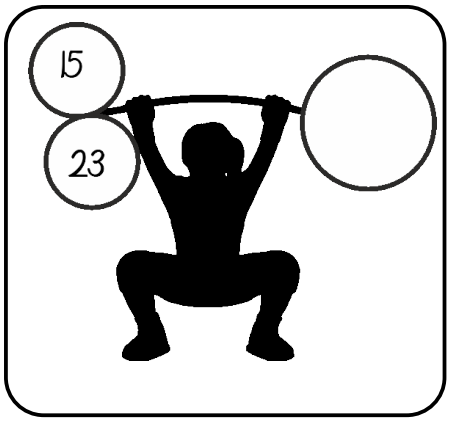

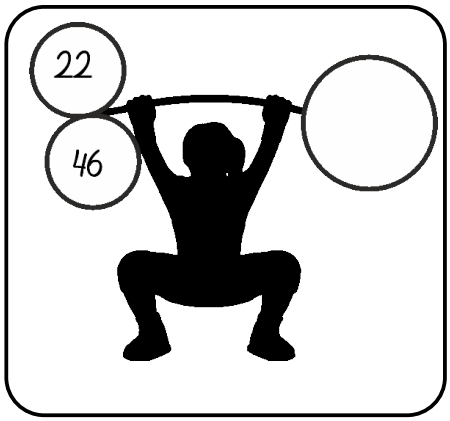

Hvad skal der stå i den tomme kugle, for at der er lige meget på hver side?

2019 © mattip.dk

Husk at indberette dette ark til Copydan, hvis du er Copydan-skole

Vægtløfteren (0) 3

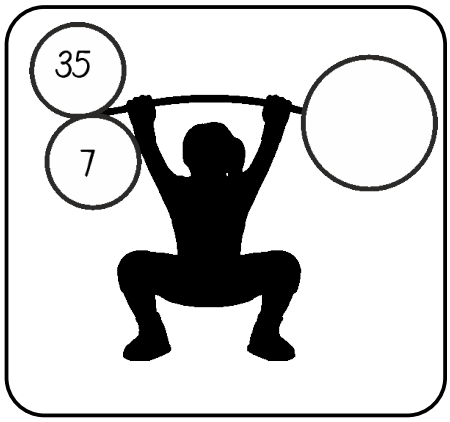

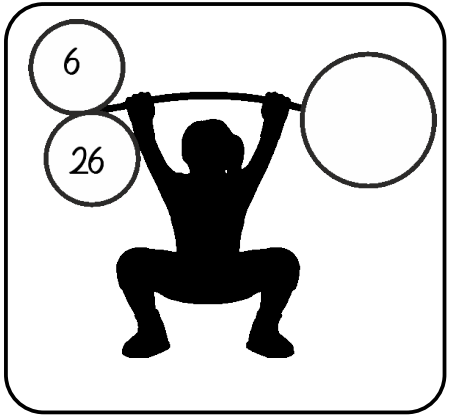

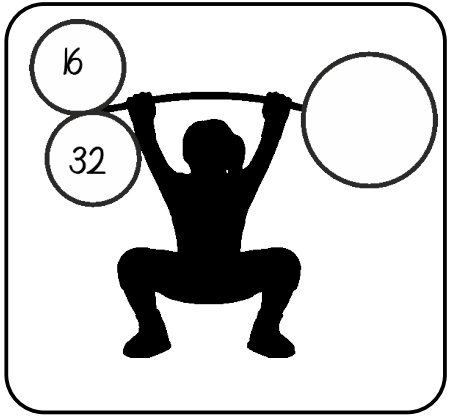

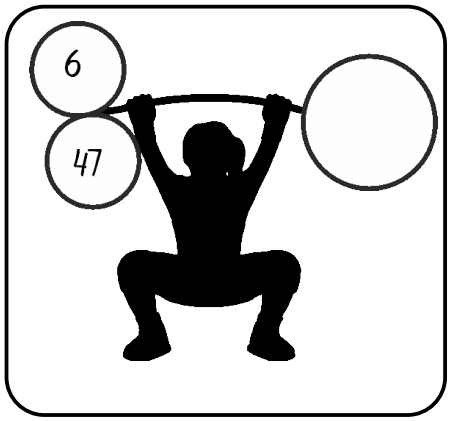

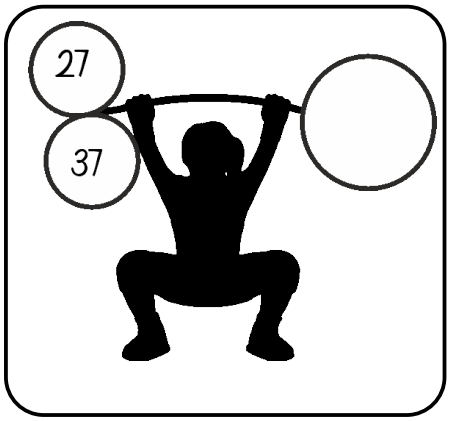

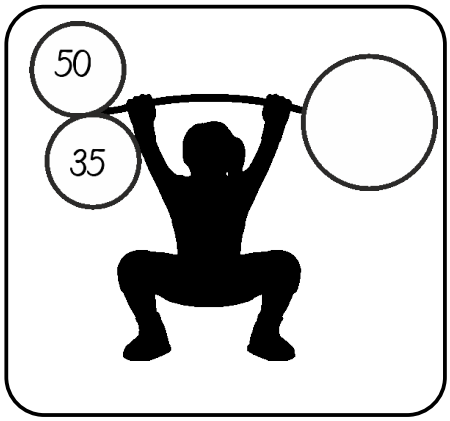

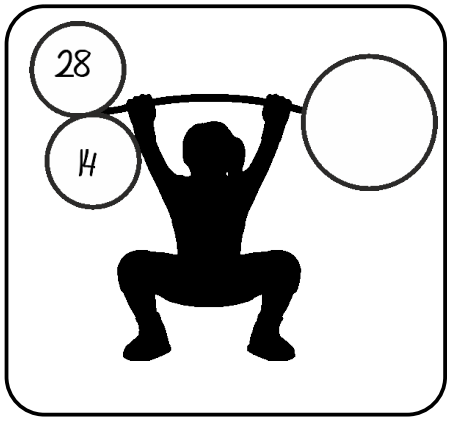

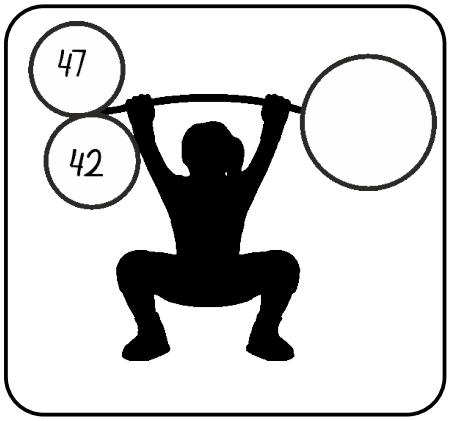

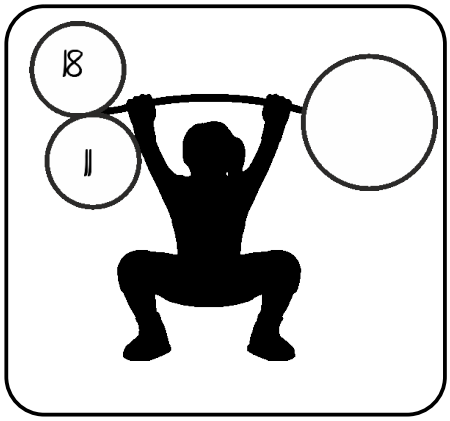

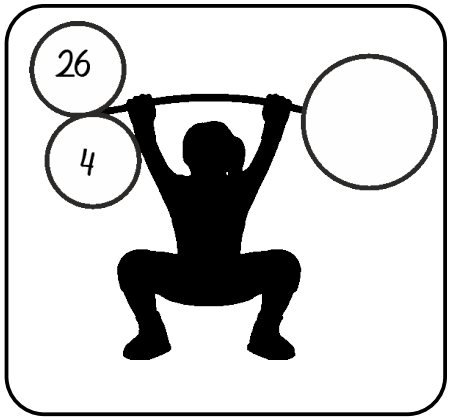

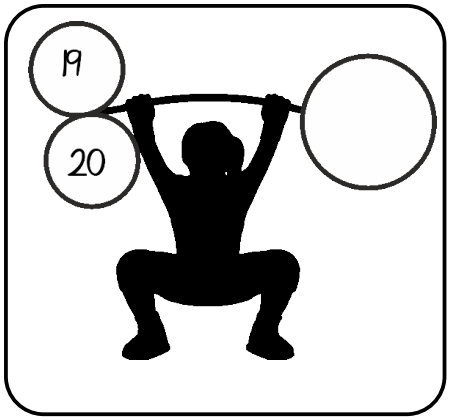

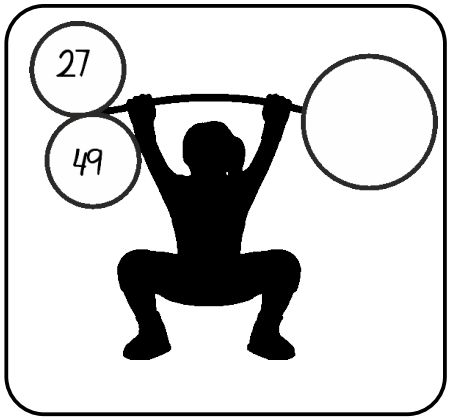

Hvad skal der stå i den tomme kugle, for at der er lige meget på hver side?

2019 © mattip.dk

Husk at indberette dette ark til Copydan, hvis du er Copydan-skole

Vægtløfteren (0) 4

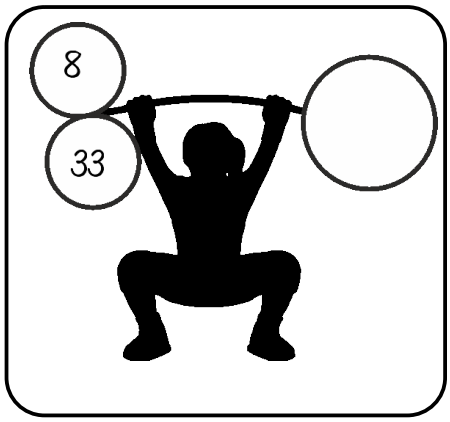

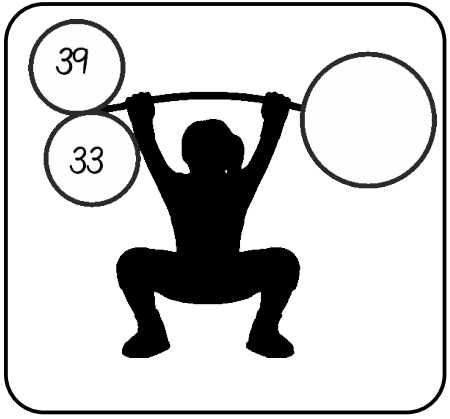

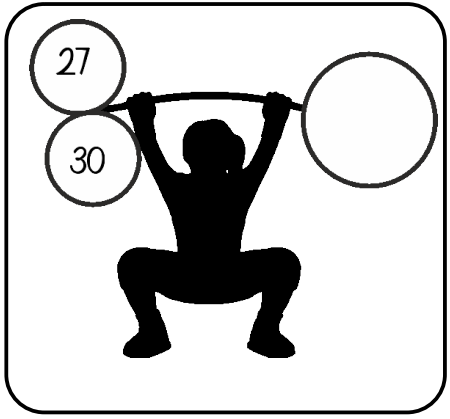

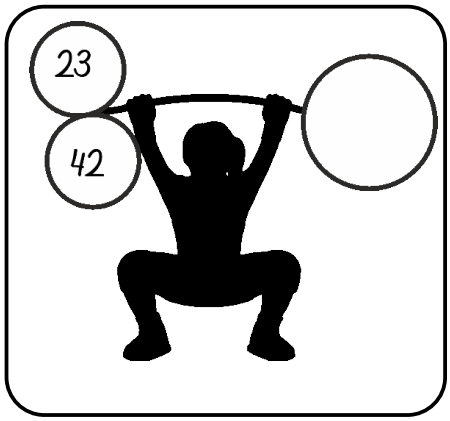

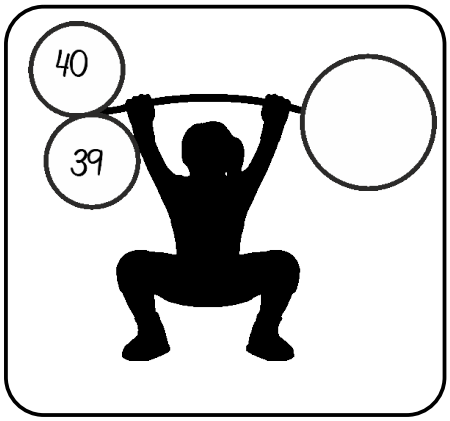

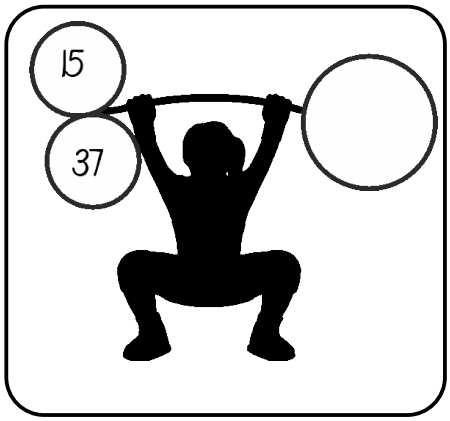

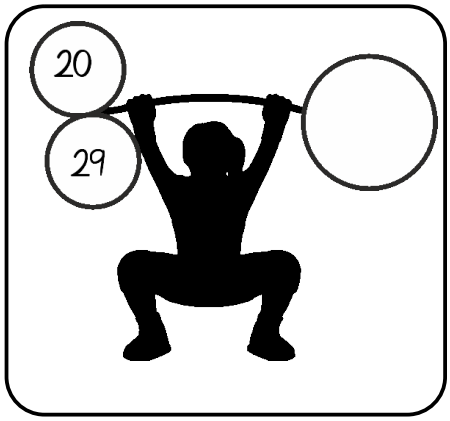

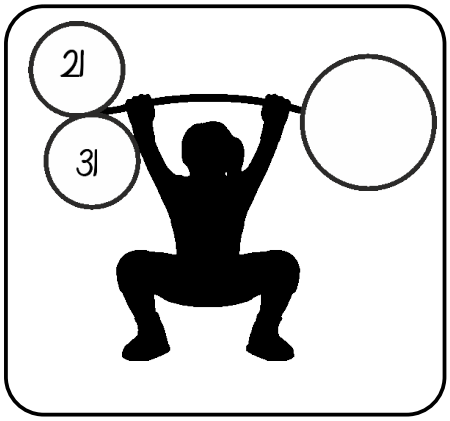

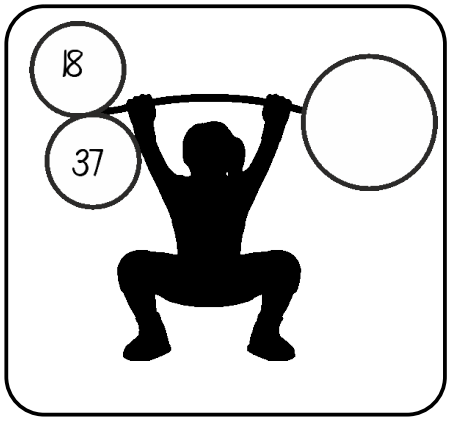

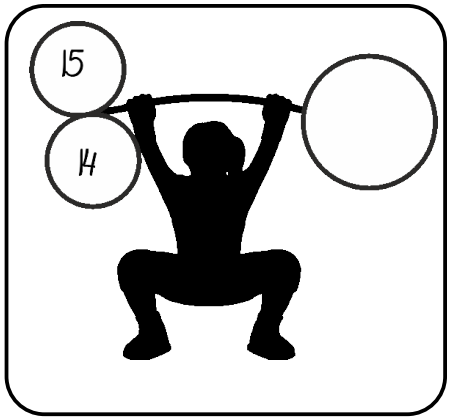

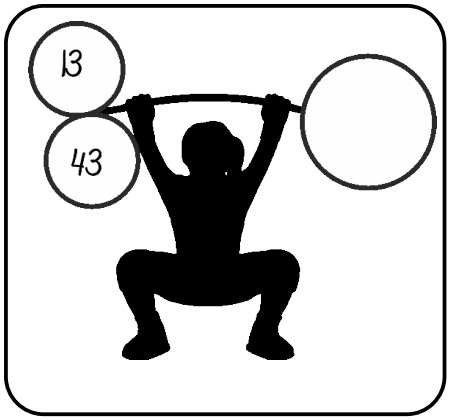

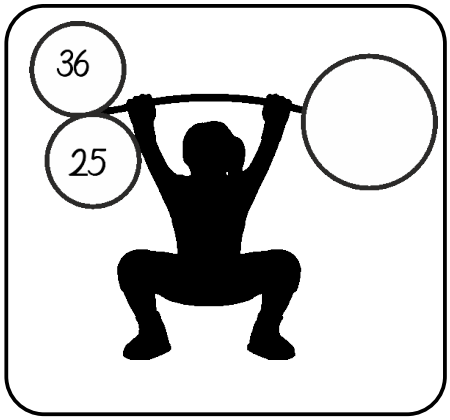

Hvad skal der stå i den tomme kugle, for at der er lige meget på hver side?

2019 © mattip.dk

Husk at indberette dette ark til Copydan, hvis du er Copydan-skole

Vægtløfteren (0) 5

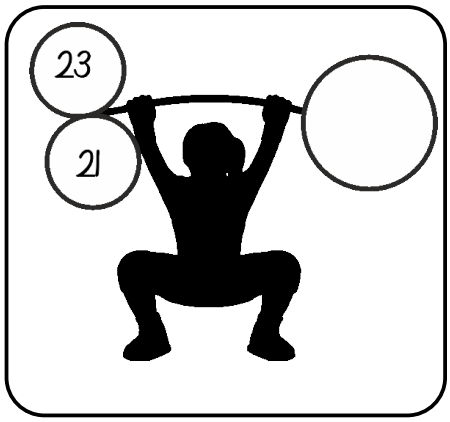

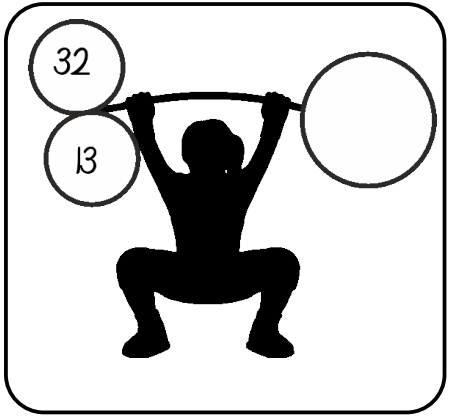

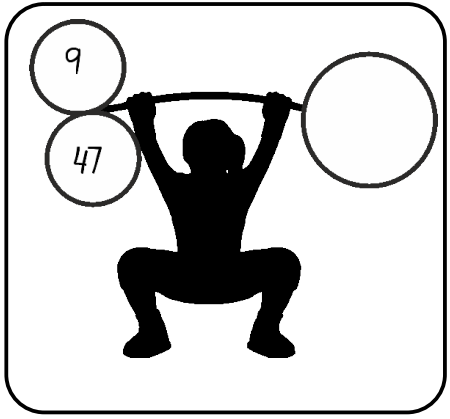

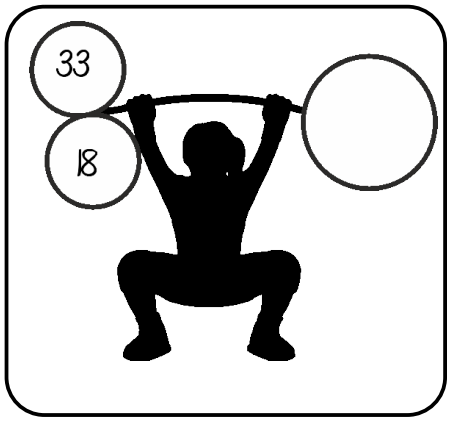

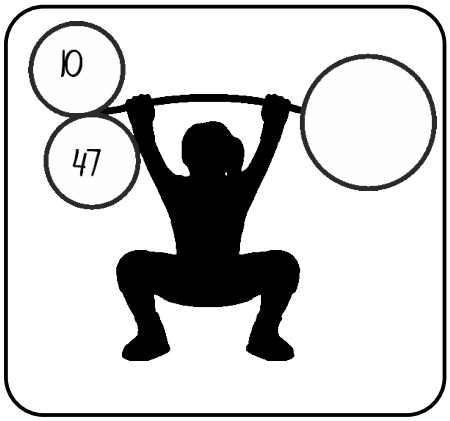

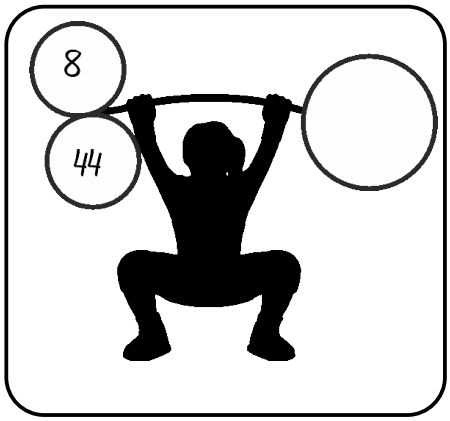

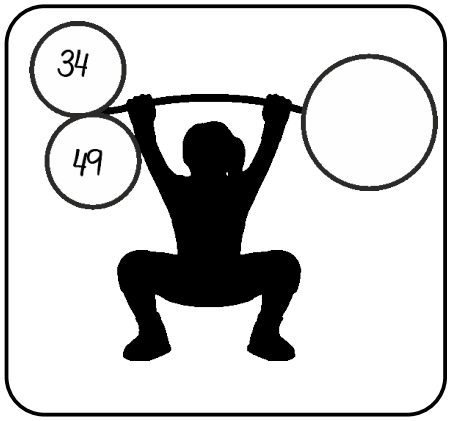

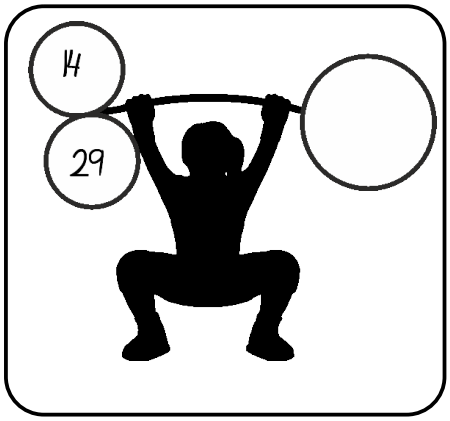

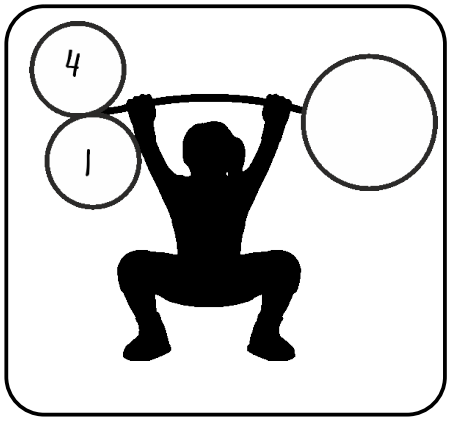

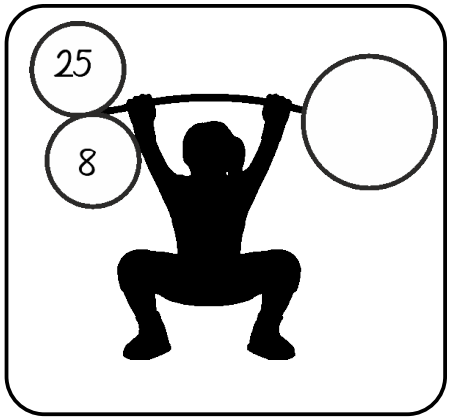

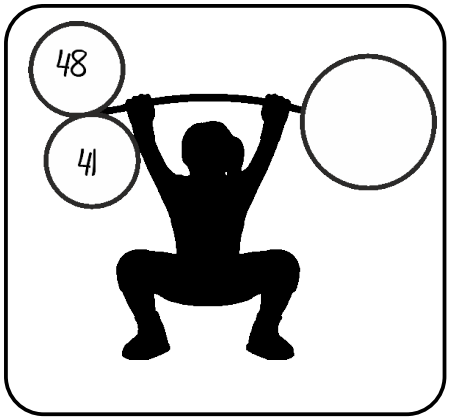

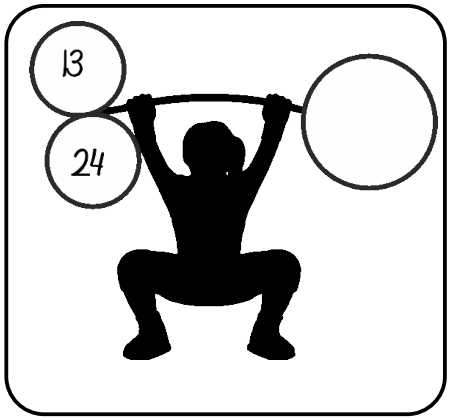

Hvad skal der stå i den tomme kugle, for at der er lige meget på hver side?

2019 © mattip.dk

Husk at indberette dette ark til Copydan, hvis du er Copydan-skole